Name:_____

TANGY TUESDAY

PACK	LEVEL	WEEK
1	A	11

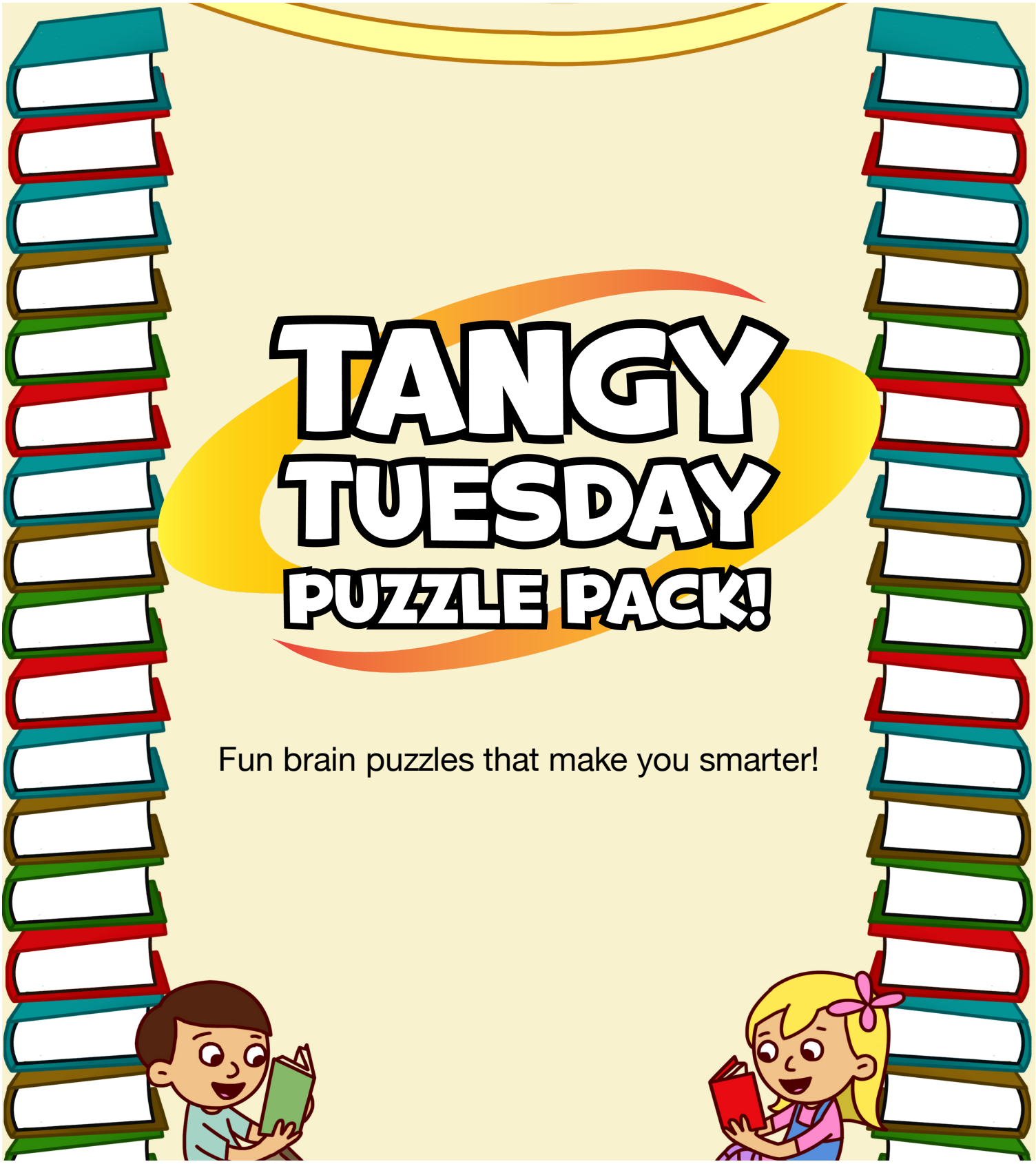

www.TANGMATH.com

© 2018-2019 Tang Company

Name:_____

DIGICROSS

PACK	LEVEL	WEEK
1	A	11

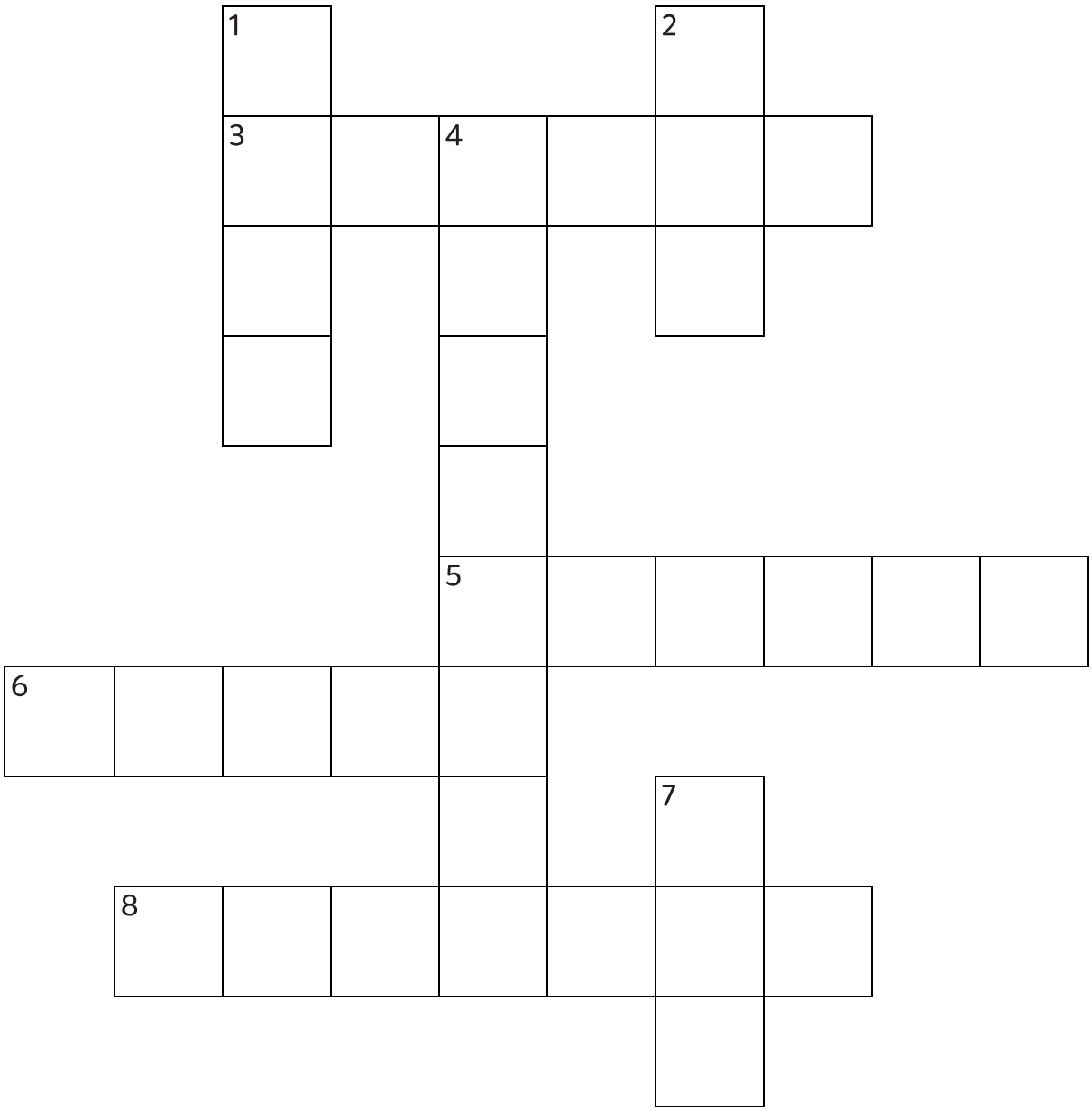

Complete the crossword by filling in a word that fits each clue.

eighteen false ten eleven twelve one less morning

ACROSS
3. 6 + 5
5. 10 + 2
6. 2 + 3 = 8 - 4
8. kids wake up in the ____

DOWN
1. 24 is ____ than 28
2. 12 - 2
4. 9 + 9
7. 18 has ____ ten

www.TANGMATH.com © 2018-2019 Tang Company

Name:_____

SNAKE

PACK	LEVEL	WEEK
1	A	11

Fill in each blank box in order, combining the numbers from the previous two boxes.

5	+5		-7		+1		-2	
								+4
	-5		+2		-1	6		
+1								-2
	+6		-3		-1		+3	

11	-5				+3		-7	
		-5		-2				+9
	+3						-1	
-3				+8		-9		
	+1		-1				+7	9

www.TANGMATH.com

© 2018-2019 Tang Company

Name:_____

NUMTANGA

PACK	LEVEL	WEEK
1	A	11

In each empty box, write the matching value between adjacent cards.

7	
	fifteen

0	
	seven

10	
	zero

1	
	ten

4	
	six

15	
	three

6	
	twenty

3	
	four

9	
	eight

WWW.TANGMATH.com

© 2018-2019 Tang Company

Name:_____

KAKOOMA

PACK	LEVEL	WEEK
1	A	11

In each 4-number group, find the one number that is the sum of two other numbers.
Use all 4 sums to create a final puzzle, then solve for the final answer.

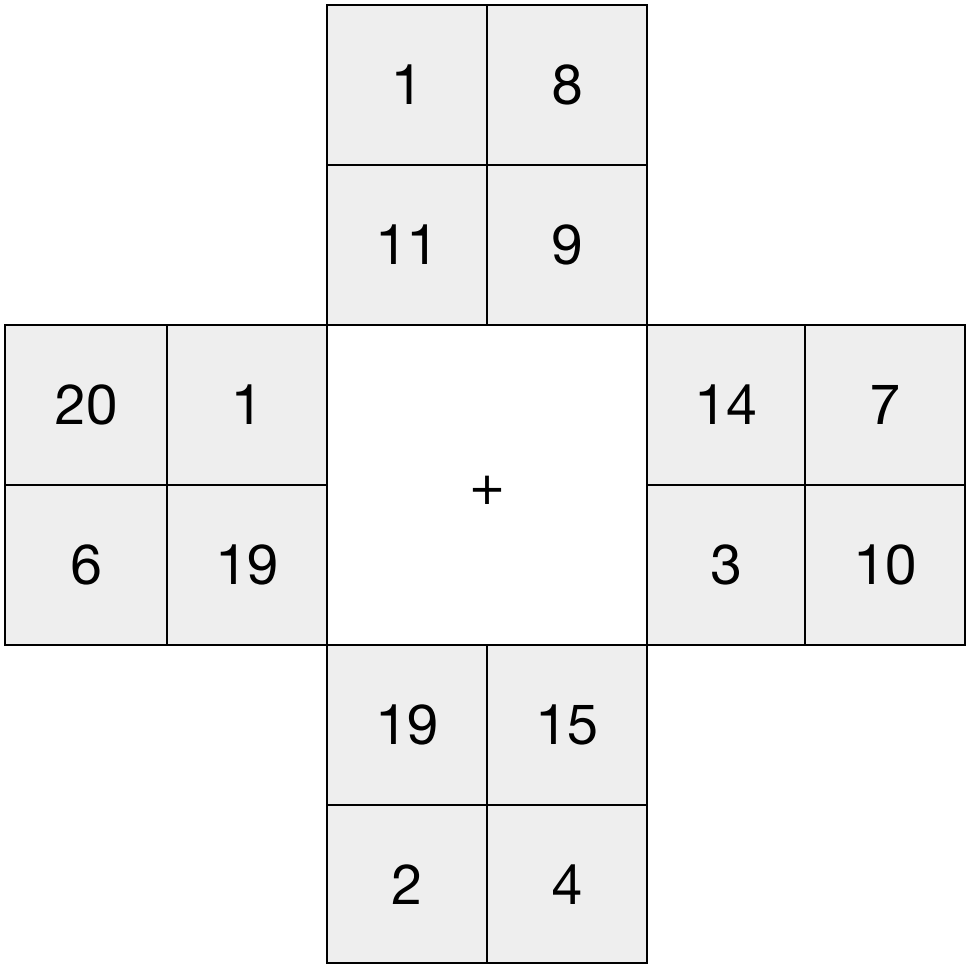

Final Puzzle

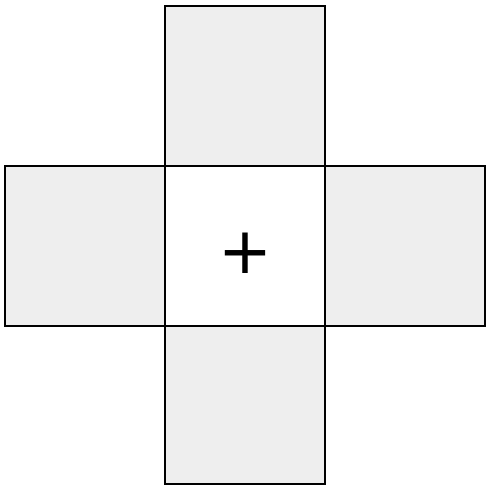

Final Answer

www.TANGMATH.com

© 2018-2019 Tang Company

Name:_____

EQUATO

PACK	LEVEL	WEEK
1	A	11

Fill in the empty boxes to make every horizontal and vertical equation correct.
Read equations left to right and top to bottom. Use every number in the bank once.

2 3 4 5 6

	+		=	8
+		=		−
1	=		−	4
=		−		=
7	−		=	

WWW.TANGMATH.com
© 2018-2019 Tang Company