Name:_____

TANGY TUESDAY

PACK	LEVEL	WEEK
1	A	7

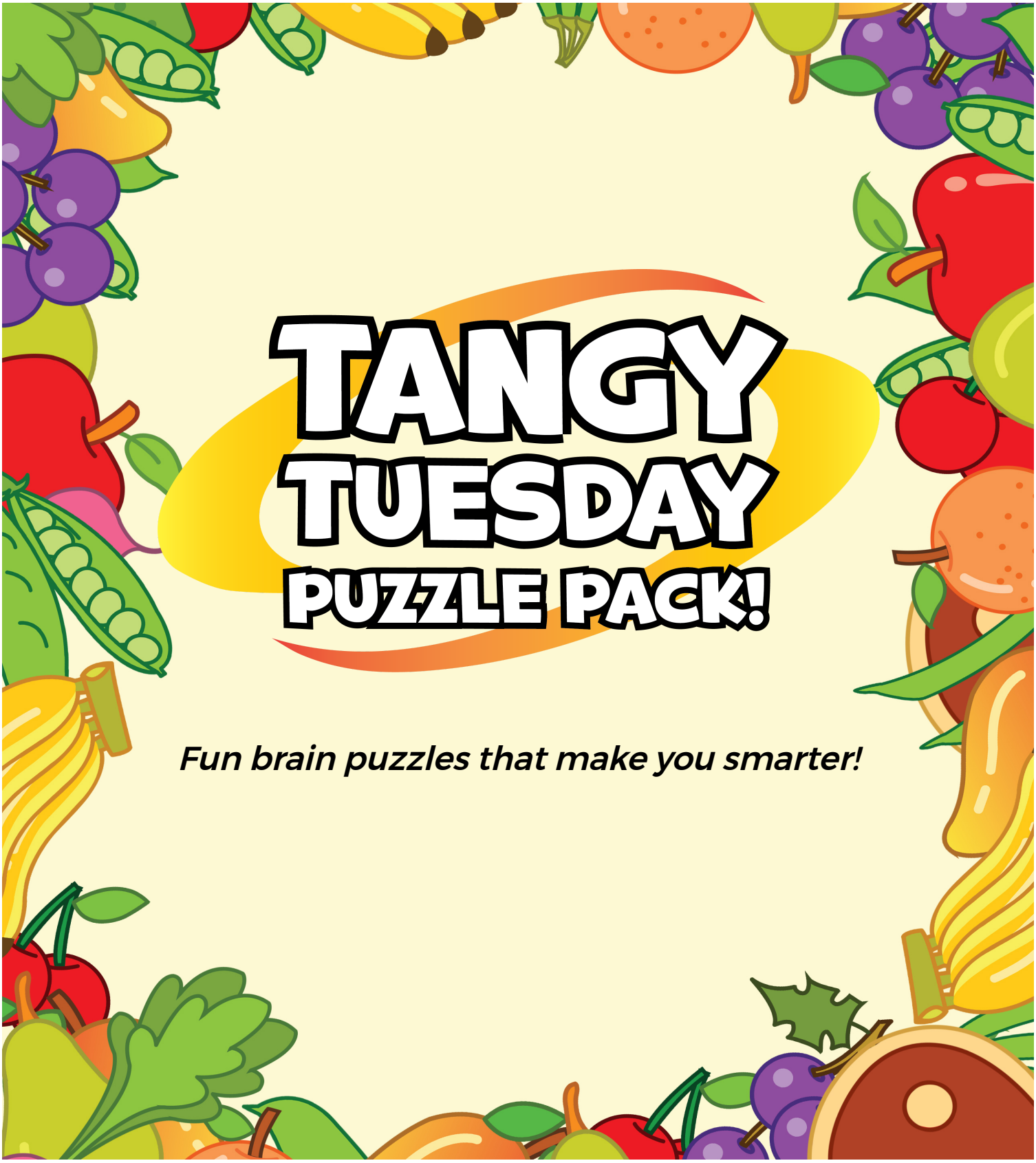

 © 2018-2019 Tang Company

Name:_____

DIGICROSS

PACK	LEVEL	WEEK
1	A	7

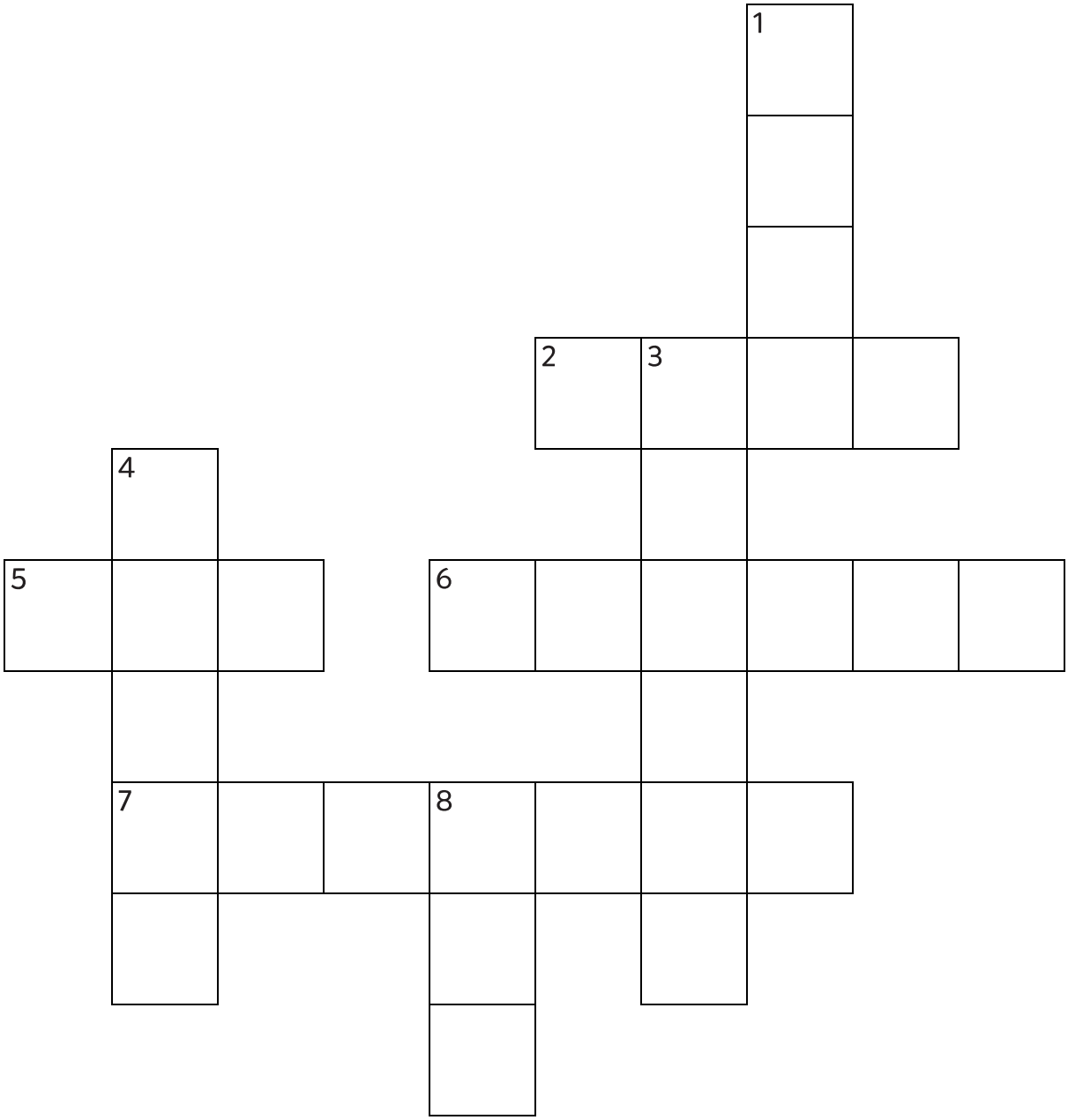

Complete the crossword by filling in a word that fits each clue.

ten false day twelve less ones eleven sixteen

ACROSS
2. 56 is ____ than 58
5. kids go to school during the ____
6. 6 + 6
7. 10 + 6

DOWN
1. 17 has 7 ____
3. 8 + 3
4. 2 + 3 = 8 - 4
8. 13 - 3

© 2018-2019 Tang Company

Name:_____

SNAKE

PACK	LEVEL	WEEK
1	A	7

Fill in each blank box in order, combining the numbers from the previous two boxes.

9	-2		+2		+1		-7	
								-1
	-4		+1		+2		+1	
+7								
	-7		+2		-3		+3	4

6	+1				+2		-4	
		-4		+2				+8
	-2						-5	
+6				-5		-1		
	+1		-2				-1	2

© 2018-2019 Tang Company

Name:_____

NUMTANGA

PACK	LEVEL	WEEK
1	A	7

In each empty box, write the matching value between adjacent cards.

8	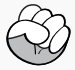
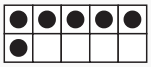	one

15	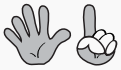
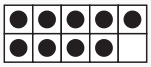	three

5	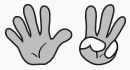
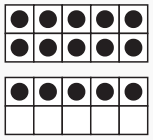	two

1	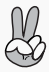
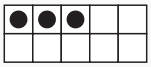	ten

9	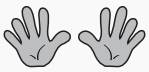
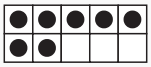	eight

0	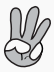
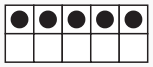	seven

6	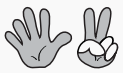
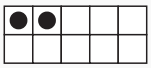	twenty

3	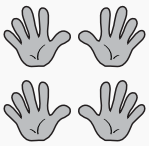
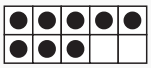	four

2	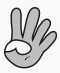
	nine

www.TANGMATH.com

© 2018-2019 Tang Company

Name:_____

KAKOOMA

PACK	LEVEL	WEEK
1	A	7

In each 4-number group, find the one number that is the sum of two other numbers.
Use all 4 sums to create a final puzzle, then solve for the final answer.

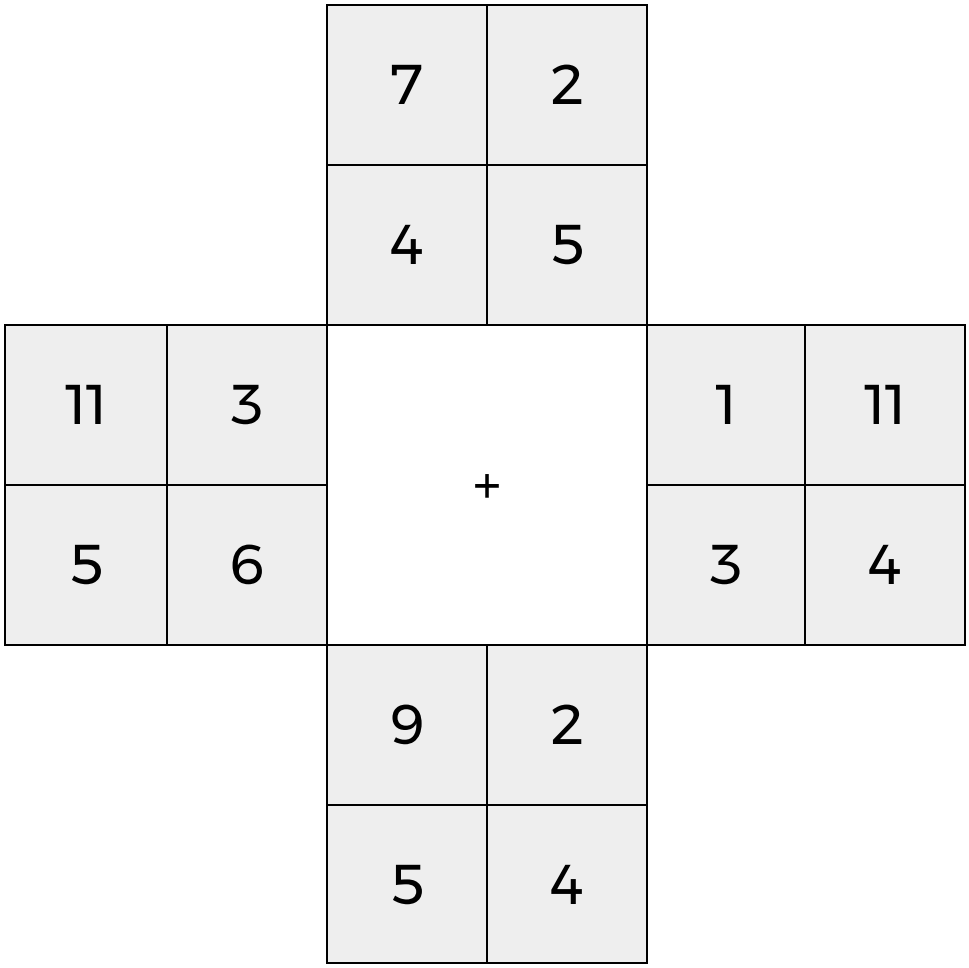

Final Puzzle

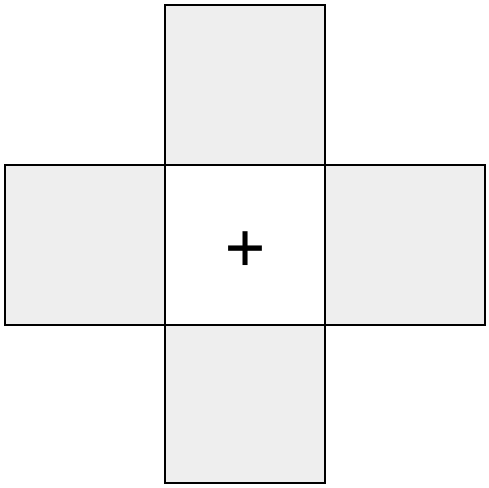

Final Answer

www.TANGMATH.com
© 2018-2019 Tang Company

Name:_____

EQUATO

PACK	LEVEL	WEEK
1	A	7

Fill in the empty boxes to make every horizontal and vertical equation correct.
Read equations left to right and top to bottom. Use every number in the bank once.

2 3 4 5 6

1	=		−	4
+		−		=
	+		=	8
=		=		−
7	−		=	

© 2018-2019 Tang Company