Name:_____

TANGY TUESDAY

PACK	LEVEL	WEEK
1	B	11

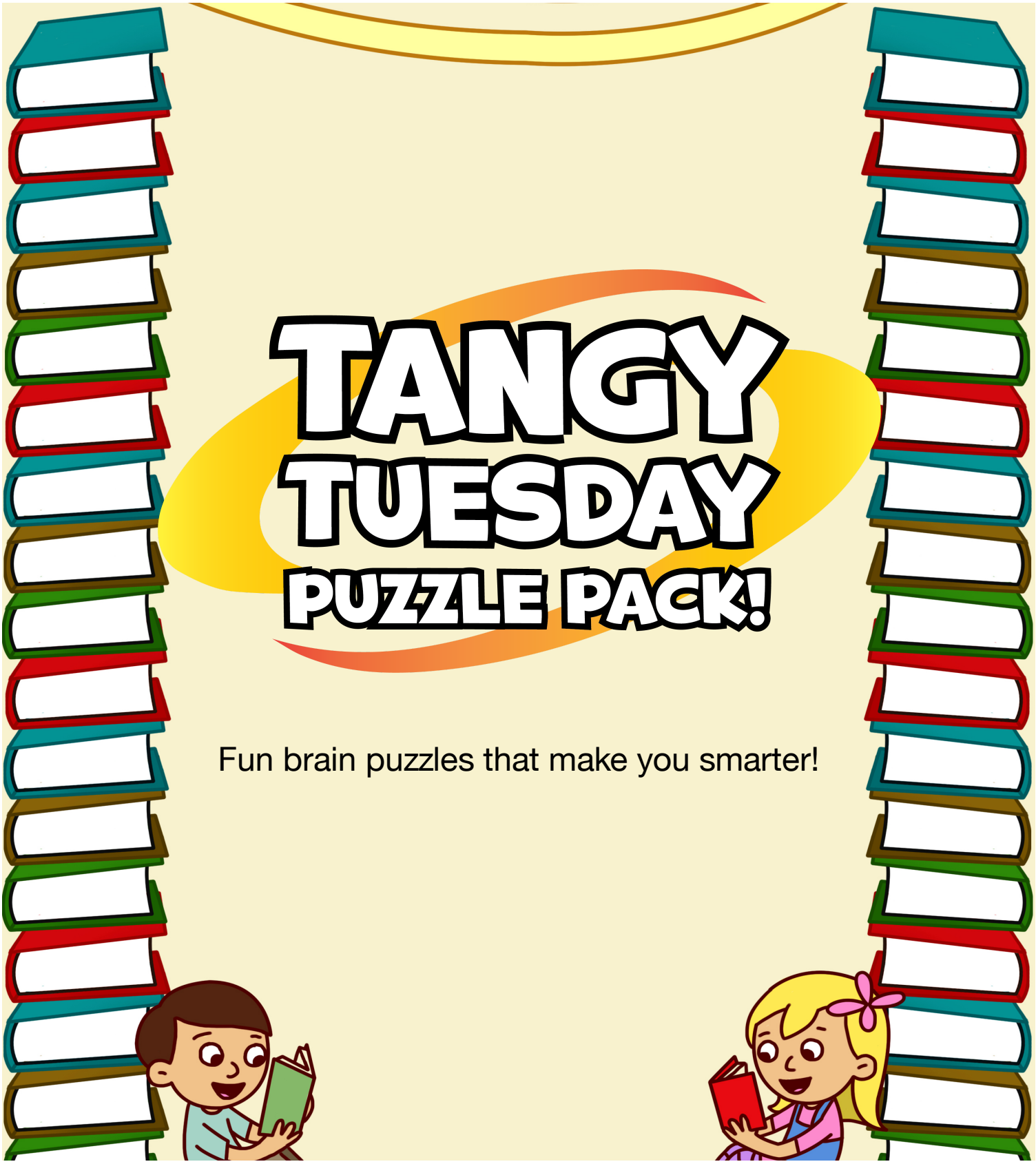

www.TANGMATH.com

© 2018-2019 Tang Company

Name:_____

DIGICROSS

PACK	LEVEL	WEEK
1	B	11

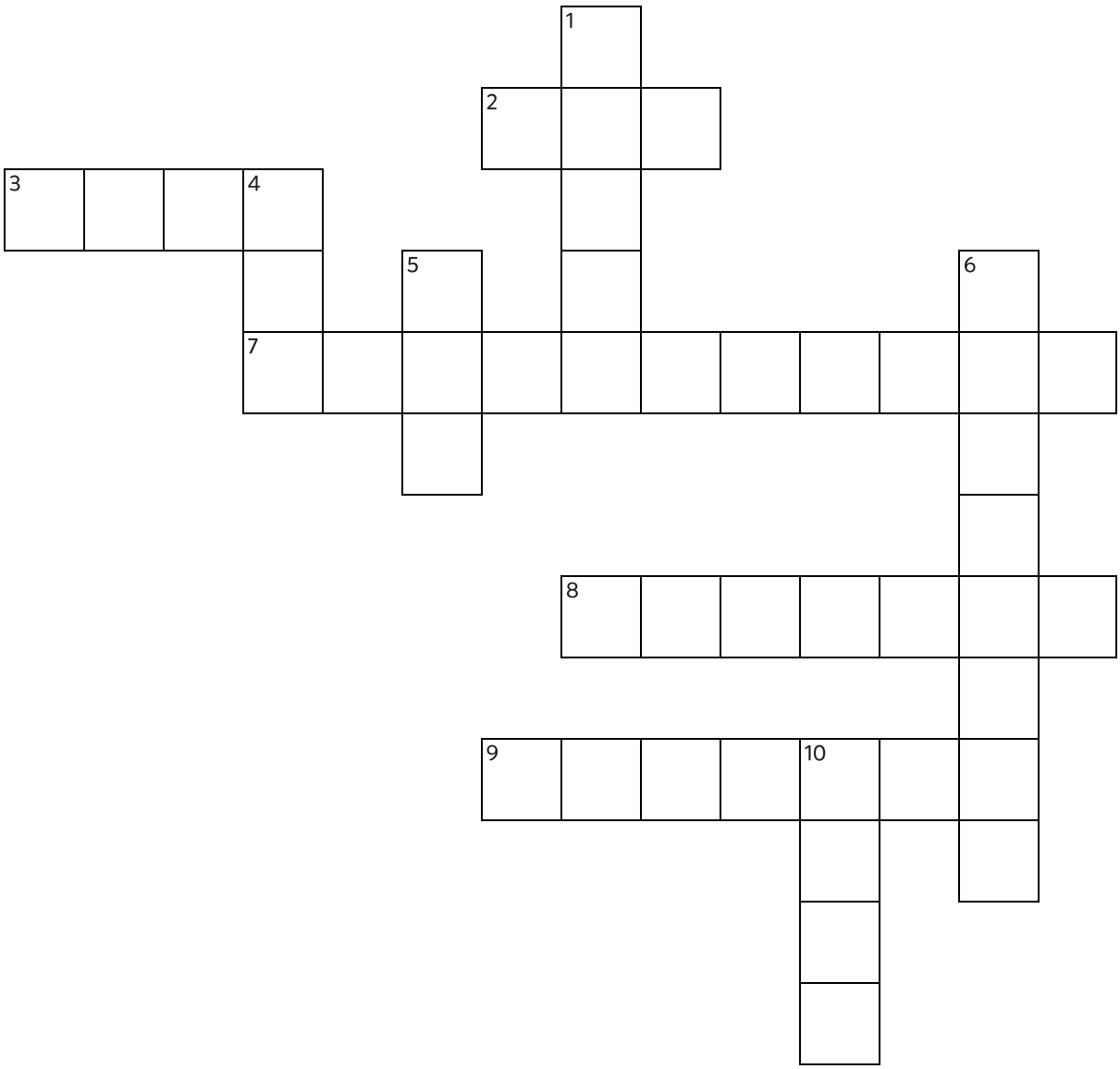

Complete the crossword by filling in a word that fits each clue.

greater foot eight quarters ten one tens ninety-four seventy six

ACROSS
2. 5 + ____ = 11
3. 1 inch is shorter than 1 ____
7. 60 + 30 + 4
8. 976 = 900 + ____ + 6
9. 649 is ____ than 643

DOWN
1. 12 - 4
4. 2 rows of 5 hats are ____ hats
5. 1 penny = ____ ¢
6. 4 ____ make a whole
10. 187 = 1 hundred + 8 ____ + 7 ones

www.TANGMATH.com
© 2018-2019 Tang Company

Name:_____

SNAKE

PACK	LEVEL	WEEK
1	B	11

Fill in each blank box in order, combining the numbers from the previous two boxes.

22			-15				-23	
-10		+9		+15		+22		+23
-1		+15		-11		-6		-3
	-5				-7			25

12	+14		-4		-6		+14	
								-19
	+8		-11		+9	21		
+10								-10
	-6		-17		+12		+15	

www.TANGMATH.com

© 2018-2019 Tang Company

Name:_____

NUMTANGA

PACK	LEVEL	WEEK
1	B	11

In each empty box, write the matching value between adjacent cards.

15	10+8
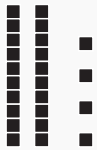	twelve

19	20+1
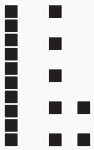	eighteen

17	10+1
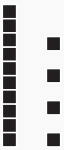	twenty four

12	10+4
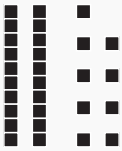	nineteen

21	20+4
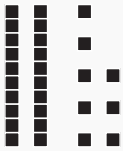	twenty nine

28	10+9
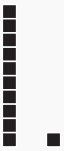	fifteen

13	20+8
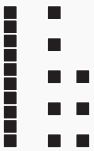	fourteen

24	10+6
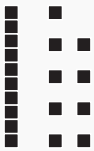	thirteen

14	10+5
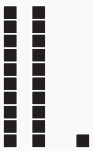	sixteen

WWW.TANGMATH.com

© 2018-2019 Tang Company

Name:_____

KAKOOMA

PACK	LEVEL	WEEK
1	B	11

In each 6-number group, find the one number that is the sum of two other numbers.
Use all 6 sums to create a final puzzle, then solve for the final answer.

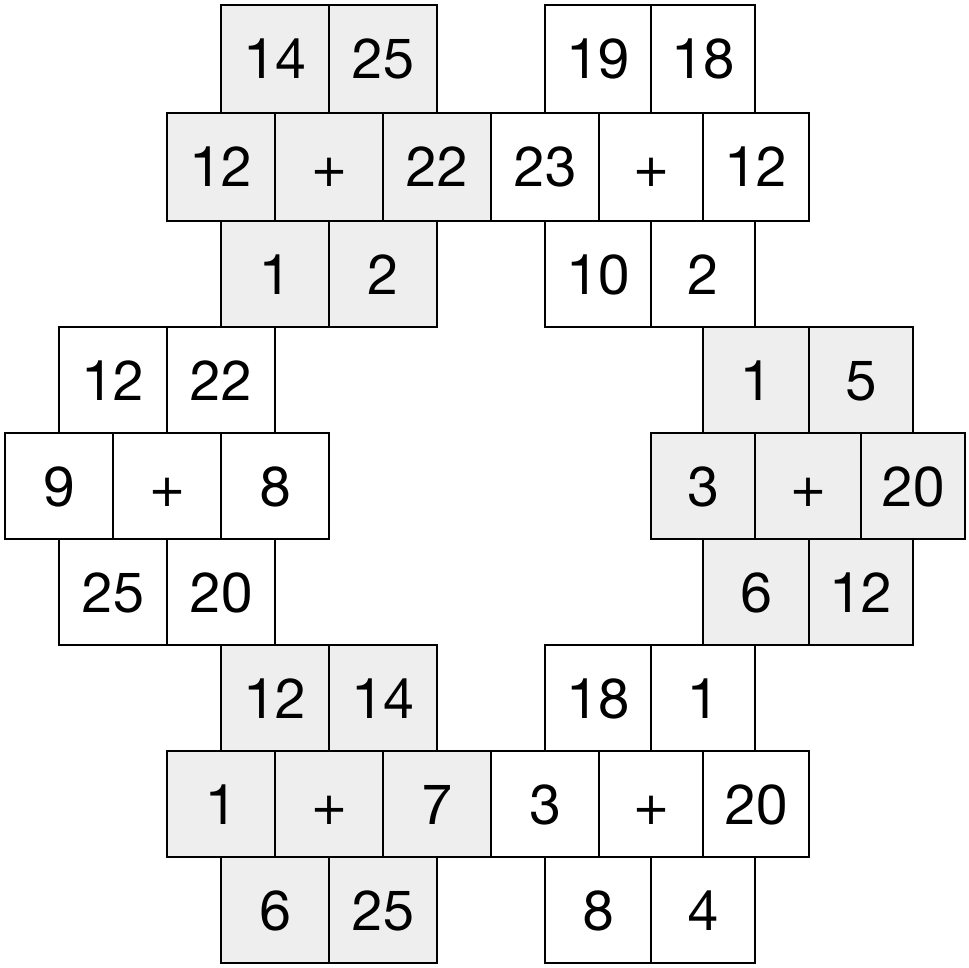

Final Puzzle

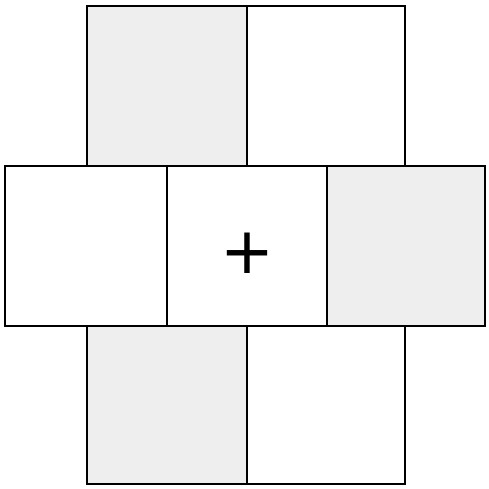

Final Answer

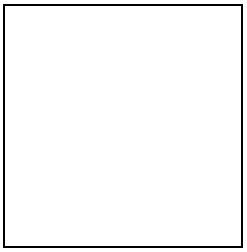

WWW.TANGMATH.com
© 2018-2019 Tang Company

Name:_____

EQUATO

PACK	LEVEL	WEEK
1	B	11

Fill in the empty boxes to make every horizontal and vertical equation correct.
Read equations left to right and top to bottom. Use every number in the bank once.

1	2	3	4	5	6
7	=	8	−	6	+	5
−		−		−		−
3	+	2	−		=	
=		+		+		=
9	+		−	4	=	7
−		=		=		−
	=	8	−		+	

www.TANGMATH.com
© 2018-2019 Tang Company