Name:_____

TANGY TUESDAY

PACK	LEVEL	WEEK
1	C	3

We the People

TANGY TUESDAY PUZZLE PACK!

Fun brain puzzles that make you smarter!

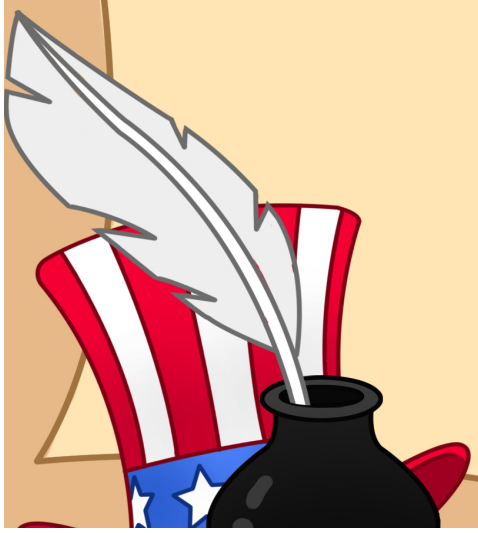

© 2018-2019 Tang Company

Name:_____

DIGICROSS

PACK	LEVEL	WEEK
1	C	3

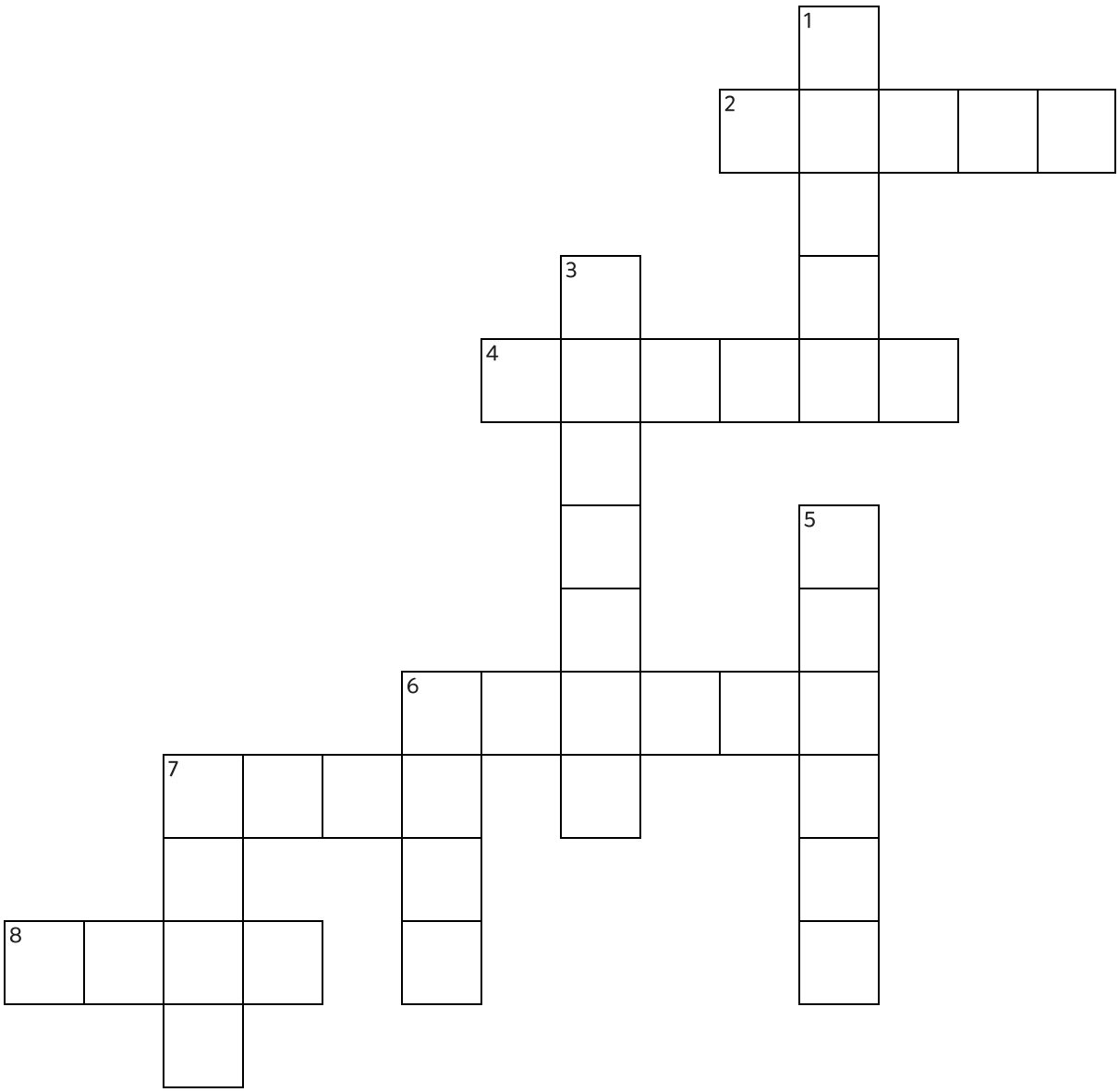

Complete the crossword by filling in a word that fits each clue.

four five twelve tens sixteen twenty eight eighth sixty hour

ACROSS

2. 422 + 345 = 700 + ____ + 7
4. one of 8 equal parts
6. 3 groups with 4 in each group
7. 15 divided into 3 equal groups
8. :45 + :15 = 1 ____

DOWN

1. 3 groups of 8 = ____ groups of 3
3. area of square with side of 4
5. 947 - 621 = 300 + ____ + 6
6. 4 x 20 = 4 x 2 ____
7. 38 is closest to ____ tens

© 2018-2019 Tang Company

Name:_____

SNAKE

PACK	LEVEL	WEEK
1	C	3

Fill in each blank box in order, combining the numbers from the previous two boxes.

7			+33				+39	
+10		-37		-17		-38		+5
+8		+3		-2		+32		+1
	+17				-12			49

31	+6		-20		+13		+19	
								-46
	+5		+29		-24		+37	
-9								
	-9		-27		+4		+40	49

© 2018-2019 Tang Company

Name:_____

NUMTANGA

PACK	LEVEL	WEEK
1	C	3

In each empty box, write the matching value between adjacent cards.

64	60+8
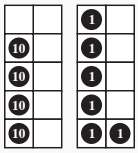	ninety five

46	50+4
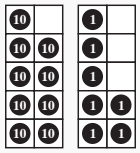	seventy eight

68	30+9
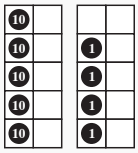	eighty seven

87	60+4
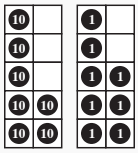	forty nine

83	80+7
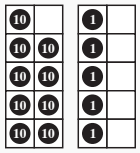	ninety seven

78	80+3
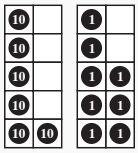	seventy three

39	40+6
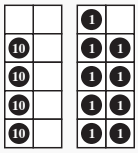	eighty three

95	70+8
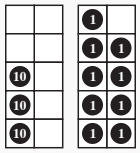	fifty six

56	70+3
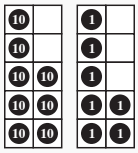	forty six

www.TANGMATH.com

© 2018-2019 Tang Company

Name:_____

KAKOOMA

PACK	LEVEL	WEEK
1	C	3

In each 6-number group, find the one number that is the sum of two other numbers.
Use all 6 sums to create a final puzzle, then solve for the final answer.

	13	24		23	18
1	+	9	22	+	9
	20	8		6	5
20	21			1	12
2	+	5		21	+	3
9	18			14	22
	15	4		17	22
1	+	22	13	+	24
	14	25		11	19

Final Puzzle

	+	

Final Answer

www.TANGMATH.com © 2018-2019 Tang Company

Name:_____

EQUATO

PACK	LEVEL	WEEK
1	C	3

Fill in the empty boxes to make every horizontal and vertical equation correct.
Read equations left to right and top to bottom. Use every number in the bank once.

1 2 3 4 5 6 7 8

	+	2	=		−	
=		+		+		+
6	+		−		=	9
+		−		−		−
3	+	4	=	9	−	
−		=		=		=
5	+		−		=	8

www.TANGMATH.com © 2018-2019 Tang Company