Name:_____

TANGY TUESDAY

PACK	LEVEL	WEEK
1	C	8

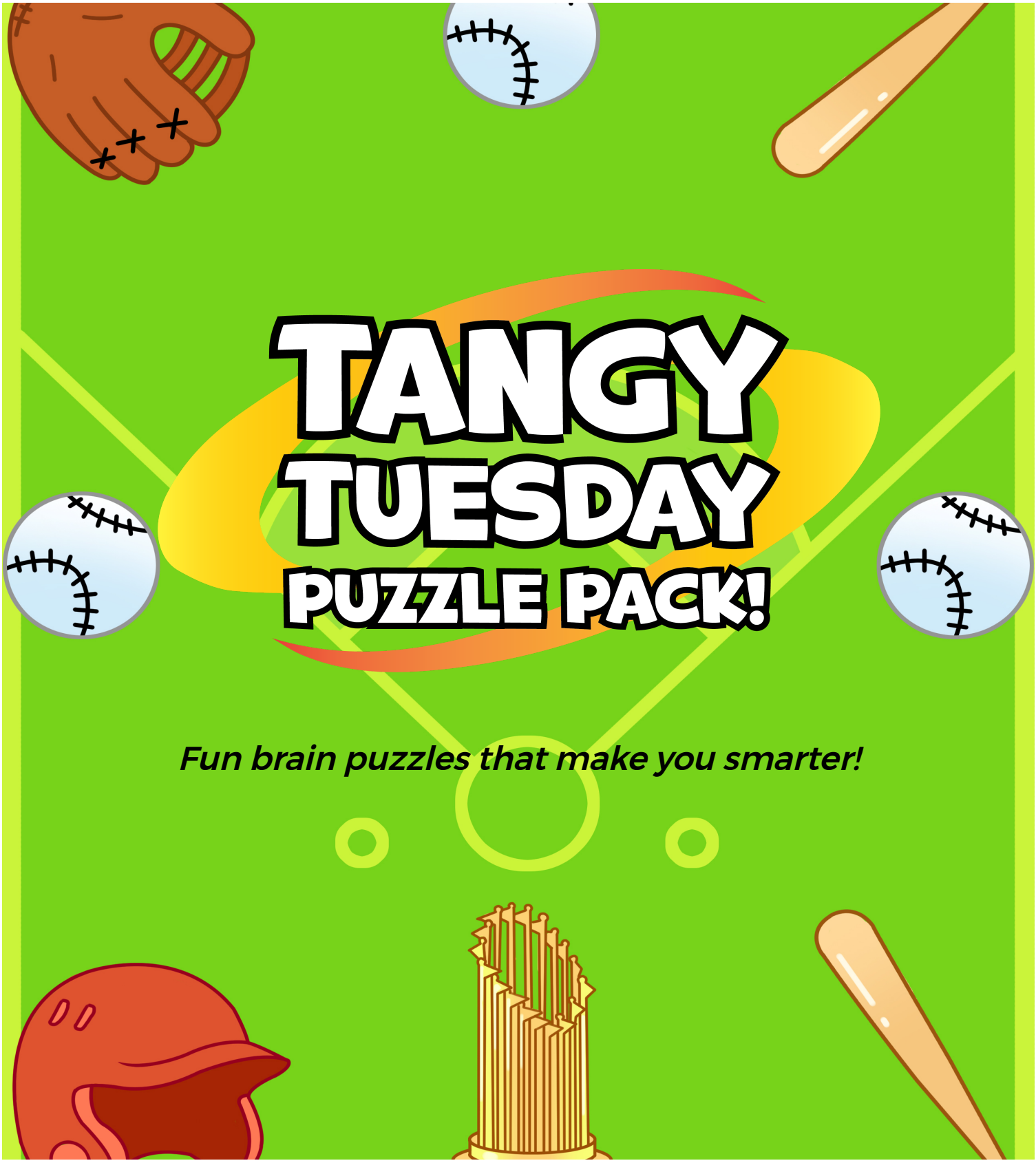

 © 2018-2019 Tang Company

Name:_____

DIGICROSS

PACK	LEVEL	WEEK
1	C	8

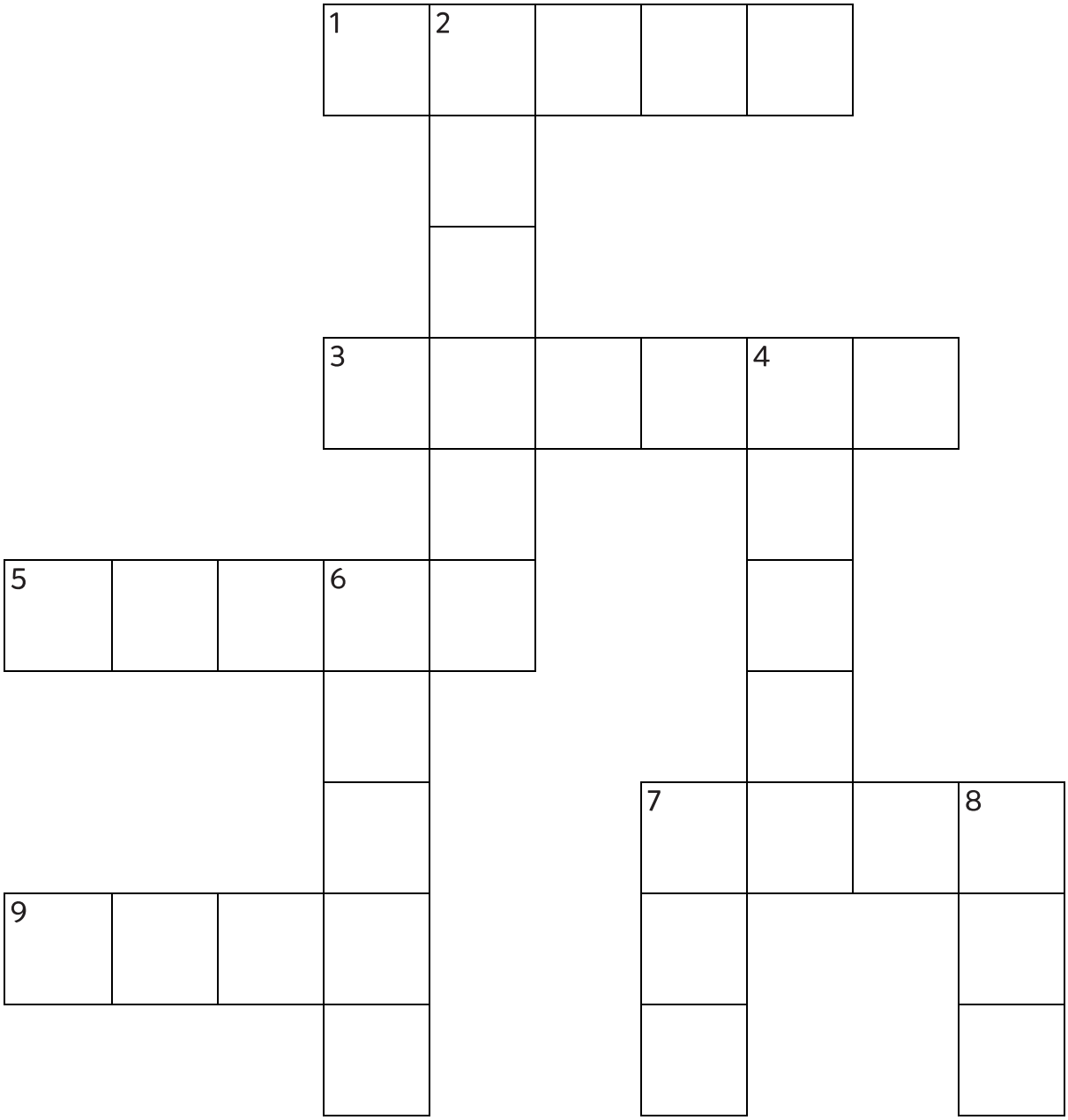

Complete the crossword by filling in a word that fits each clue.

four tens seven three thirty six ten sixty third eighty

ACROSS
1. 14 divided into 2 equal groups
3. :40 + :50 = 1 hour + ____ minutes
5. 422 + 345 = 700 + ____ + 7
7. 3 x 20 = 3 x 2 ____
9. 6 groups of 4 = ____ groups of 6

DOWN
2. 698 - 314 = 300 + ____ + 4
4. 32 is closest to ____ tens
6. one of 3 equal parts
7. 2 groups with 5 in each group
8. area of rectangle with sides 2 and 3

 © 2018-2019 Tang Company

Name:_____

SNAKE

PACK	LEVEL	WEEK
1	C	8

Fill in each blank box in order, combining the numbers from the previous two boxes.

3	+24		-23		+32		-33	
								+13
	+3		+26		-17	17		
-25								+19
	-15		+5		+12		-7	

42	-32				+17		-29	
		+28		-22				-7
	-22						-3	
-3				-1		+19		
	+18		+16				+22	43

www.TANGMATH.com © 2018-2019 Tang Company

Name:_____

NUMTANGA

PACK	LEVEL	WEEK
1	C	8

In each empty box, write the matching value between adjacent cards.

97	**40+9**
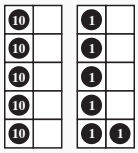	**sixty eight**

68	**30+9**
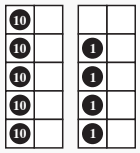	**eighty seven**

87	**60+4**
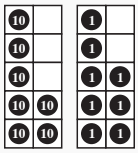	**forty nine**

39	**40+6**
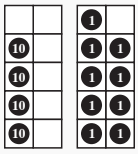	**eighty three**

46	**50+4**
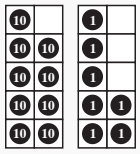	**seventy eight**

73	**90+7**
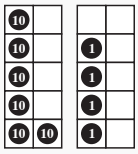	**thirty nine**

54	**50+6**
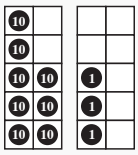	**sixty four**

95	**70+8**
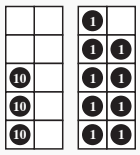	**fifty six**

49	**90+5**
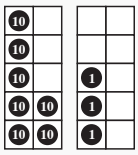	**fifty four**

www.TANGMATH.com

© 2018-2019 Tang Company

Name:_____

KAKOOMA

PACK	LEVEL	WEEK
1	C	8

In each 6-number group, find the one number that is the sum of two other numbers.
Use all 6 sums to create a final puzzle, then solve for the final answer.

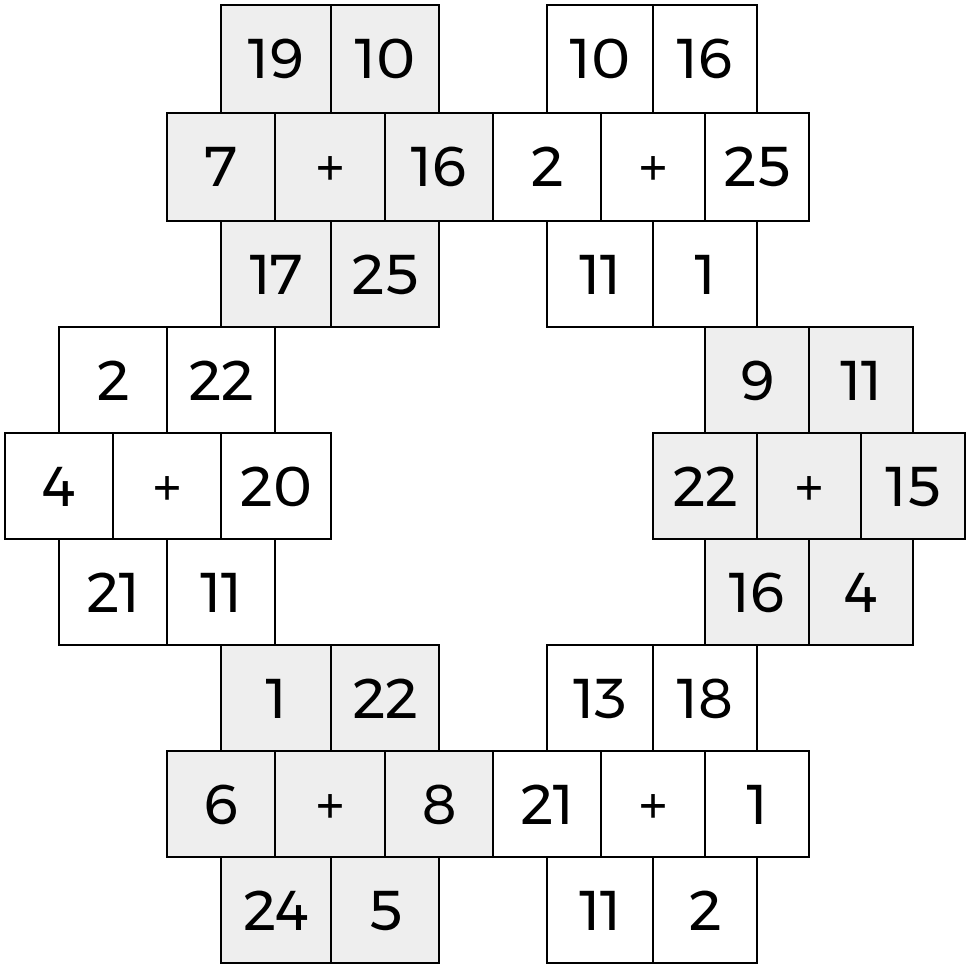

Final Puzzle

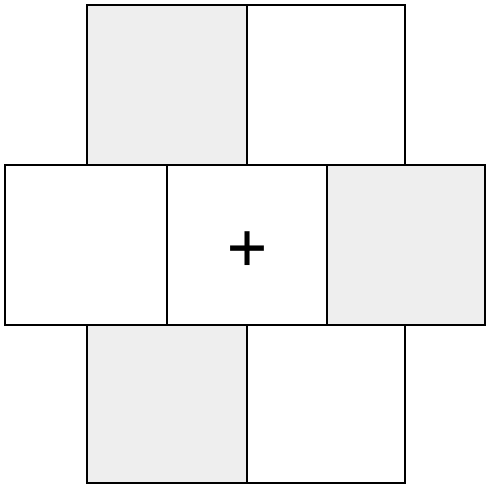

Final Answer

www.TANGMATH.com © 2018-2019 Tang Company

Name:_____

EQUATO

PACK	LEVEL	WEEK
1	C	8

Fill in the empty boxes to make every horizontal and vertical equation correct.
Read equations left to right and top to bottom. Use every number in the bank once.

1 2 3 4 5 6 7 8

	+		−		=	2
=		=		−		+
	+	9	−		=	
+		−		+		−
	=	7	+	3	−	9
−		+		=		=
	+	4	−	5	=	1

www.TANGMATH.com © 2018-2019 Tang Company