Name:_____

TANGY TUESDAY

PACK	LEVEL	WEEK
1	C	9

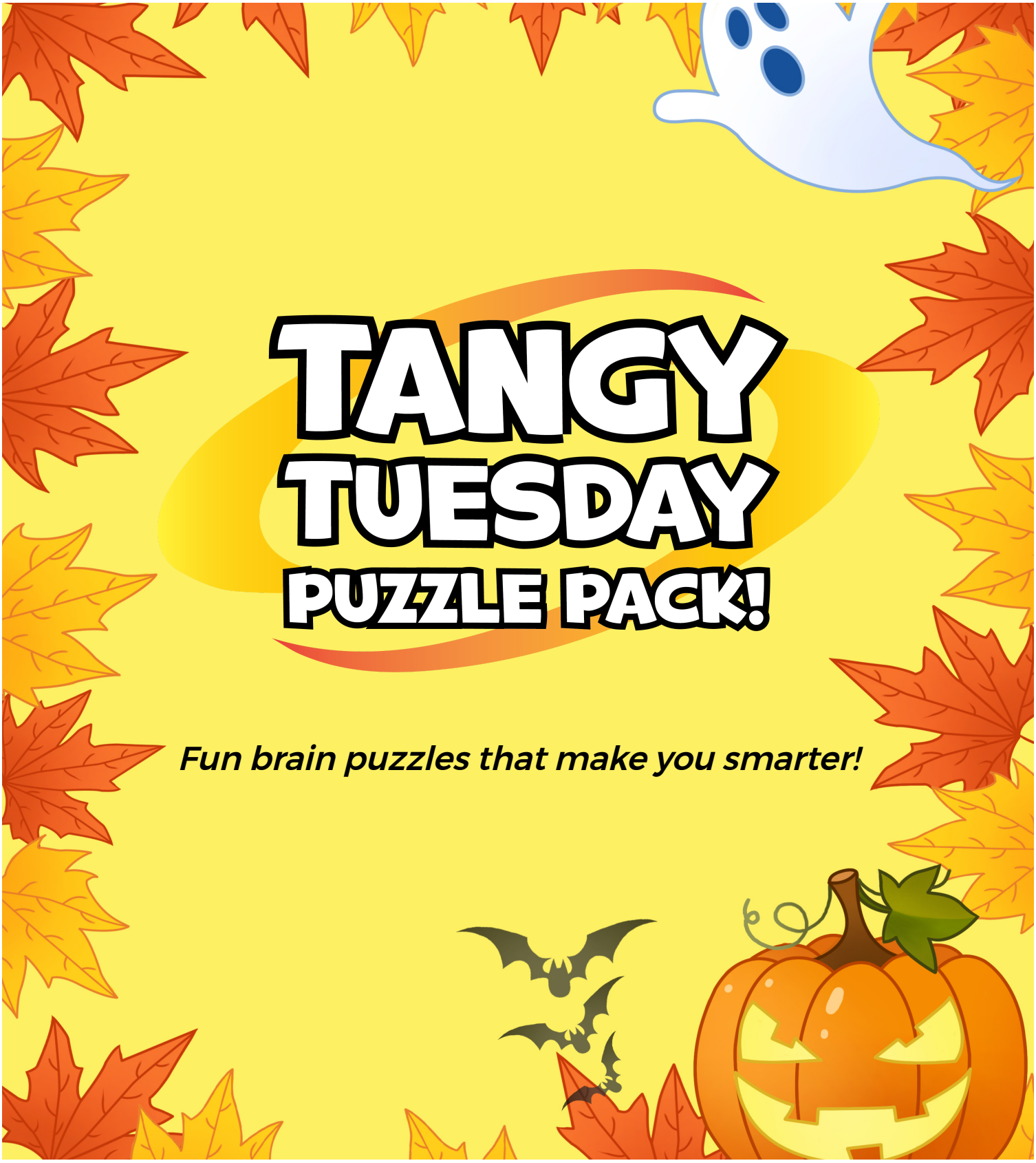

 © 2018-2019 Tang Company

Name:_____

DIGICROSS

PACK	LEVEL	WEEK
1	C	9

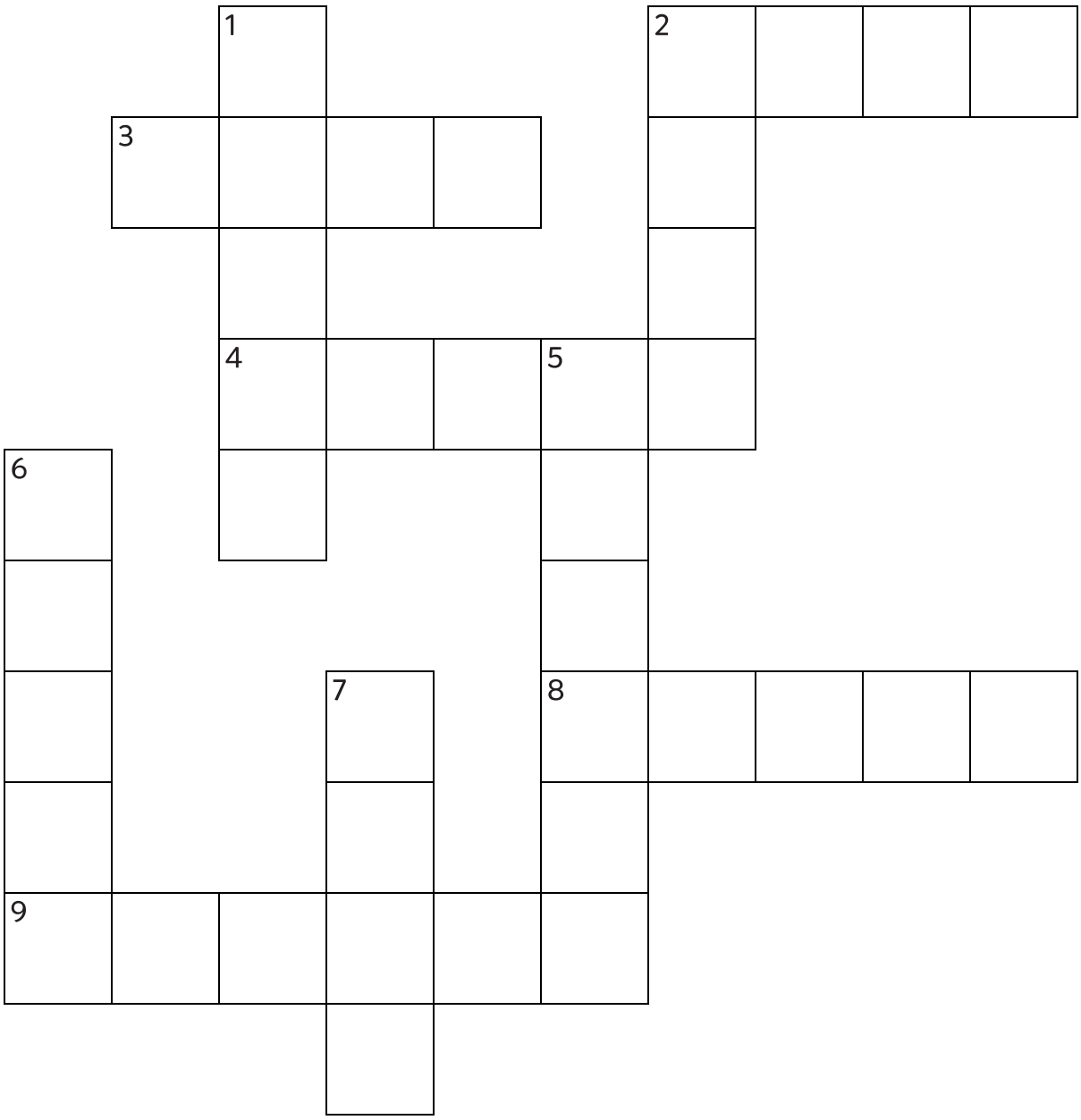

Complete the crossword by filling in a word that fits each clue.

fifth tens nine three five eighty twenty hours four eight

ACROSS

2. 38 is closest to ____ tens
3. 3 groups with 3 in each group
4. 5 groups of 3 = ____ groups of 5
8. 2:45 = 2 ____ + 45 minutes
9. 936 - 511 = 400 + ____ + 5

DOWN

1. one of 5 equal parts
2. 15 divided into 3 equal groups
5. 354 + 131 = 400 + ____ + 5
6. area of rectangle with sides 2 and 4
7. 3 x 30 = 3 x 3 ____

© 2018-2019 Tang Company

Name:_____

SNAKE

PACK	LEVEL	WEEK
1	C	9

Fill in each blank box in order, combining the numbers from the previous two boxes.

38	-5			
		+2		
	-32			
+26				
	+4		+13	

	-11		+26	
+8				-44
			+23	
-24		+6		
			-11	19

11			-17	
+13		+27		
-9		-23		
	+30			

			+31	
-29		-24		-7
+33		+12		+4
	-16			36

© 2018-2019 Tang Company

Name:_____

NUMTANGA

PACK	LEVEL	WEEK
1	C	9

In each empty box, write the matching value between adjacent cards.

78	80+3
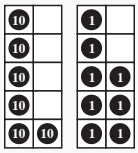	seventy three

95	70+8
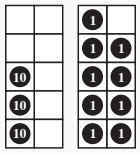	fifty six

64	60+8
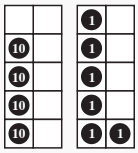	ninety five

73	90+7
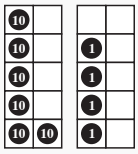	thirty nine

54	50+6
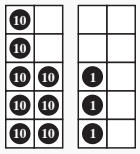	sixty four

39	40+6
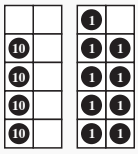	eighty three

97	40+9
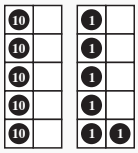	sixty eight

68	30+9
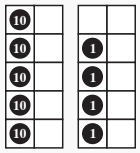	eighty seven

87	60+4
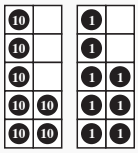	forty nine

www.TANGMATH.com

© 2018-2019 Tang Company

Name:_____

KAKOOMA

PACK	LEVEL	WEEK
1	C	9

In each 6-number group, find the one number that is the sum of two other numbers.
Use all 6 sums to create a final puzzle, then solve for the final answer.

18	9		20	13	
10	+	22	12	+	6
25	16		23	14	
2	10			3	18
23	+	3		16	+	1
24	5			22	6
1	10		24	18	
8	+	7	16	+	11
20	22		5	20	

Final Puzzle

	+	

Final Answer

www.TANGMATH.com © 2018-2019 Tang Company

Name:_____

EQUATO

PACK	LEVEL	WEEK
1	C	9

Fill in the empty boxes to make every horizontal and vertical equation correct.
Read equations left to right and top to bottom. Use every number in the bank once.

1 2 3 4 5 6 7 8

	=		+		−	9
+		−		=		+
7	−	4	=		−	
−		=		+		−
5	=	6	+		−	
=		−		−		=
3	−	2	=	8	−	

www.TANGMATH.com © 2018-2019 Tang Company