Name:_____

TANGY TUESDAY

PACK	LEVEL	WEEK
1	D	1

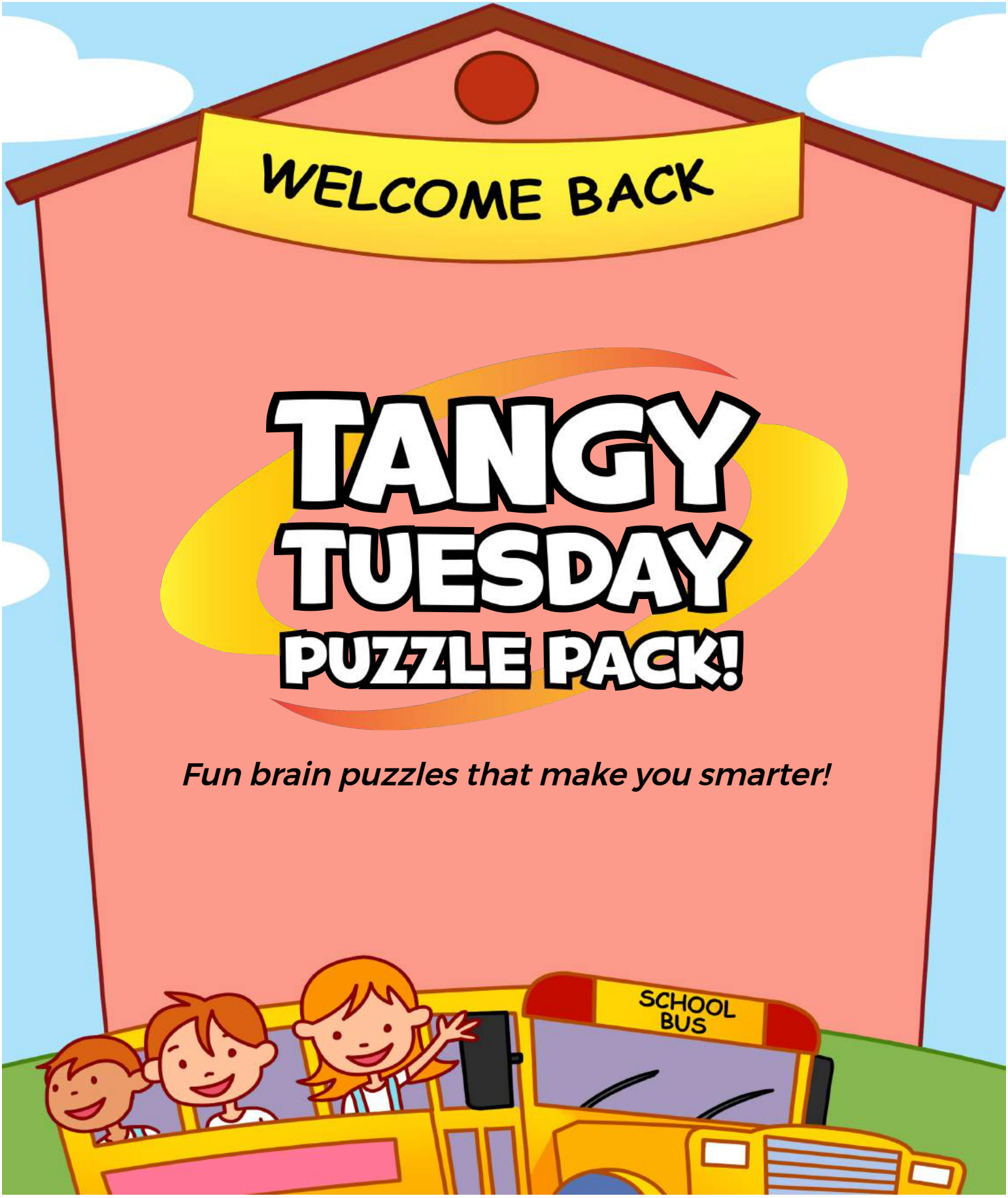

Name:_____

DIGICROSS

PACK	LEVEL	WEEK
1	D	1

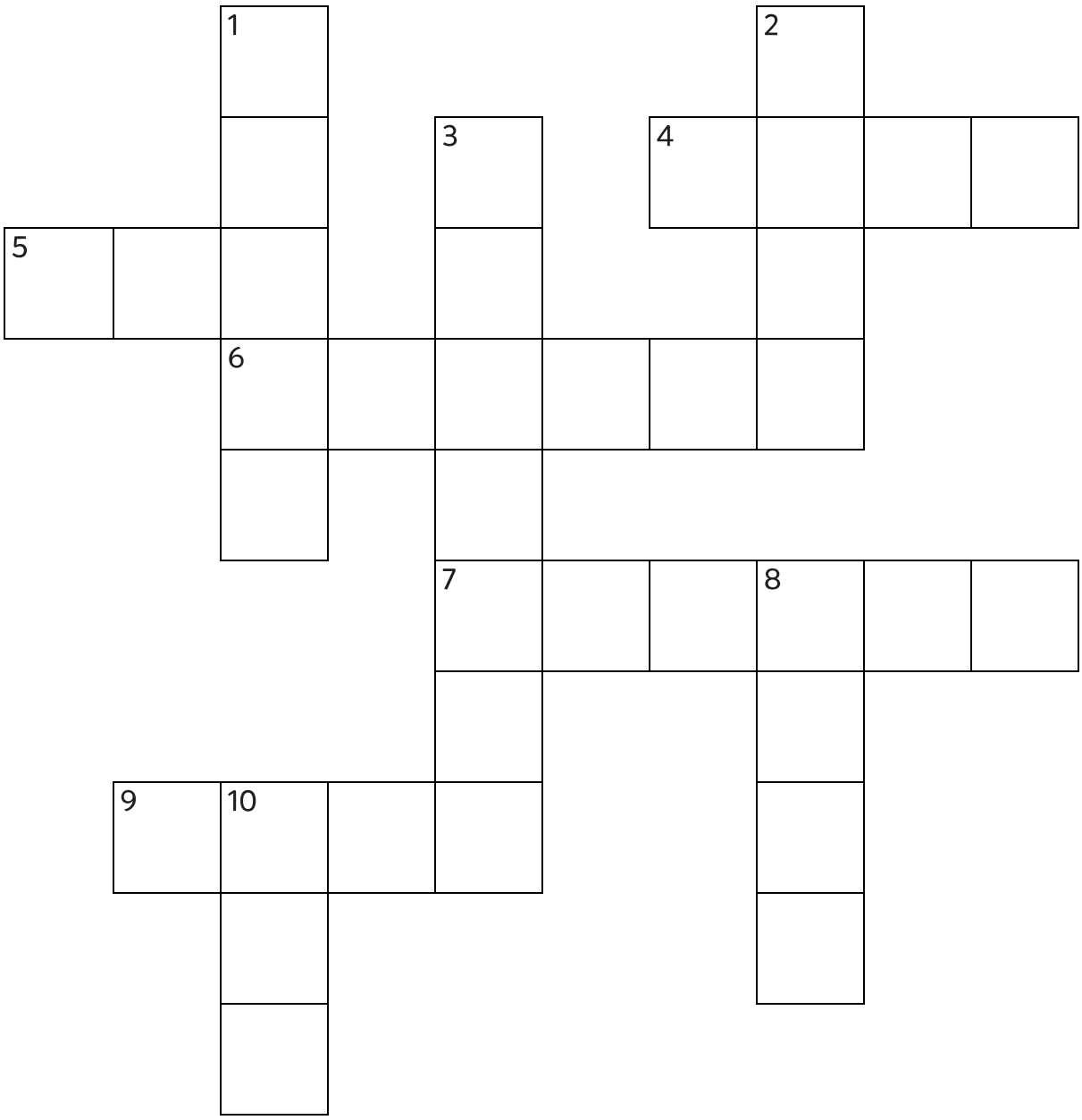

Complete the crossword by filling in a word that fits each clue.

one sixty greater five tenths four six true nine twelve

ACROSS

4. 4,800 is closest to ____ thousand
5. 4 eighths + 2 eighths = ____ eighths
6. 84 ÷ 7
7. .9 = nine ____
9. 44 is ____ times as much as 11

DOWN

1. 2 x 438 = 800 + ____ + 16
2. 81 is a multiple of ____
3. 3/10 is ____ than 2/15
8. 5,999 + 2,001 = 8,000
10. 25 ÷ 4 has remainder ____

© 2018-2019 Tang Company

Name:_____

SNAKE

PACK	LEVEL	WEEK
1	D	1

Fill in each blank box in order, combining the numbers from the previous two boxes.

2	×4		-2		÷2		×2	
								-2
	÷5		×2		+0	6		
+3								÷2
	×3		÷3		+8		×2	

4	×5				÷5		×5	
		+0		+12				-14
	÷5						÷2	
×4				×2		×3		
	-4		÷3				+1	10

www.TANGMATH.com © 2018-2019 Tang Company

Name:_____

NUMTANGA

PACK	LEVEL	WEEK
1	D	1

In each empty box, write the matching value between adjacent cards.

$.07	10¢
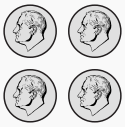	fifteen cents

$.20	1¢
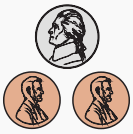	fifty cents

$.40	50¢
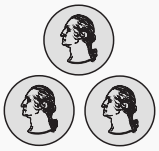	dollar

$.01	2¢
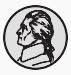	forty cents

$.15	20¢
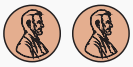	seventy five cents

$.25	100¢
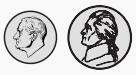	penny

$1	5¢
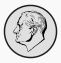	twenty cents

$.75	30¢
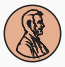	dime

$.30	40¢
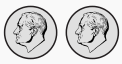	quarter

www.TANGMATH.com

© 2018-2019 Tang Company

Name:_____

KAKOOMA

PACK	LEVEL	WEEK
1	D	1

In each 6-number group, find the one number that is the product of two other numbers.
Use all 6 products to create a final puzzle, then solve for the final answer.

	6	7		9	27
42	×	40	4	×	63
	10	18		35	3
28	3			10	24
70	×	7		60	×	6
4	2			45	3
	50	5		32	63
7	×	12	72	×	7
	45	35		9	12

Final Puzzle

	+	

Final Answer

www.TANGMATH.com © 2018-2019 Tang Company

Name:_____

EQUATO

PACK	LEVEL	WEEK
1	D	1

Fill in the empty boxes to make every horizontal and vertical equation correct.
Read equations left to right and top to bottom. Use every number in the bank once.

1 2 3 4 5 6 7 8

4	−		+		=	
+		×		−		=
	+	2	−		=	9
−		=		−		+
5	=	8	÷		+	3
=		−		=		−
7	−		×	1	=	

www.TANGMATH.com © 2018-2019 Tang Company