Name:_____

TANGY TUESDAY

PACK	LEVEL	WEEK
1	D	8

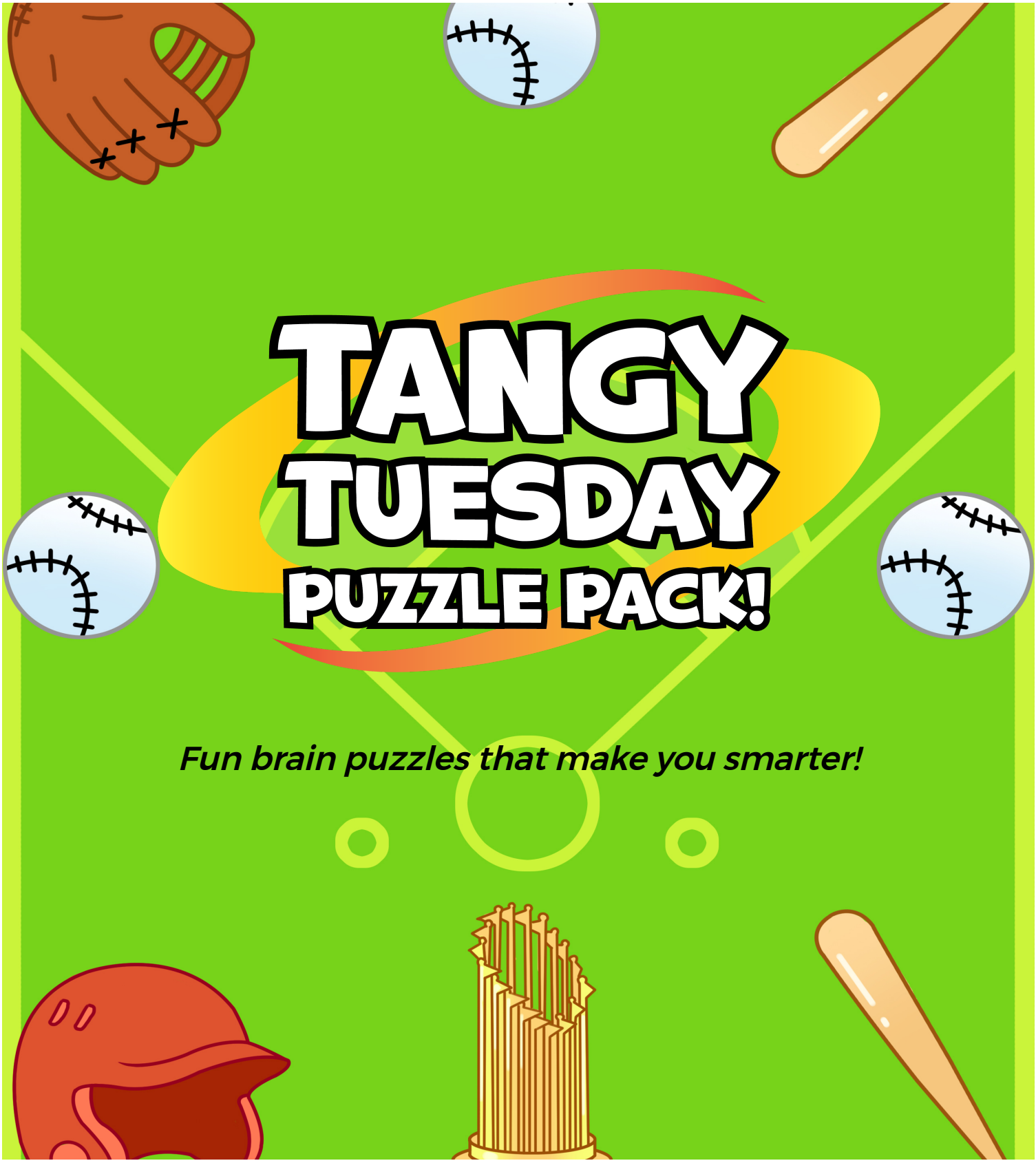

www.TANGMATH.com

© 2018-2019 Tang Company

Name:_____

DIGICROSS

PACK	LEVEL	WEEK
1	D	8

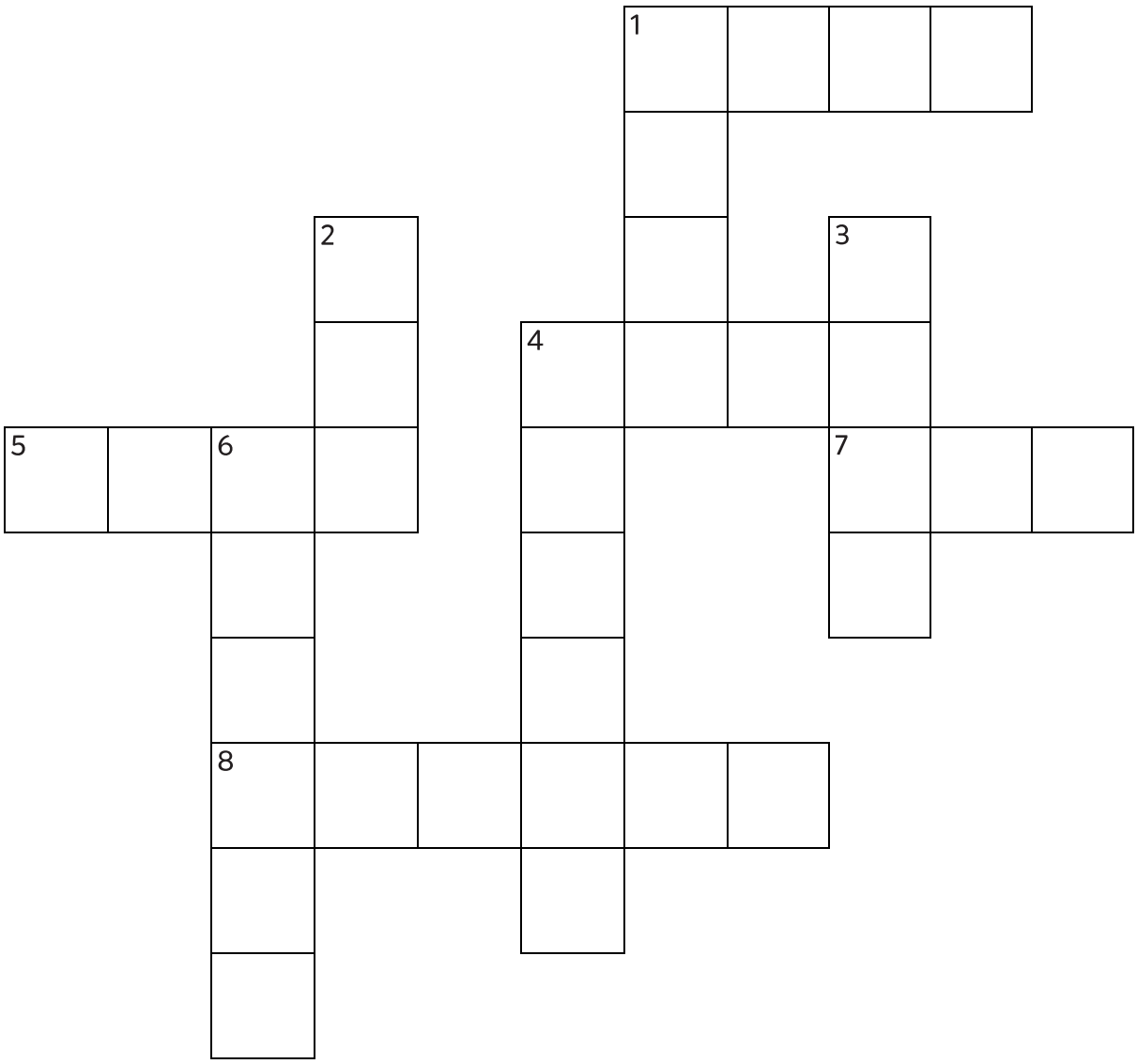

Complete the crossword by filling in a word that fits each clue.

one nine twelve four ninety true eleven six five less

ACROSS

1. 4,800 is closest to ____ thousand
4. 5,999 + 2,001 = 8,000
5. .9 = ____ tenths
7. 42 is ____ times as much as 7
8. 66 is a multiple of ____

DOWN

1. 3 fifths + 1 fifth = ____ fifths
2. 25 ÷ 4 has remainder ____
3. 3/7 is ____ than 4/5
4. 84 ÷ 7
6. 9 x 112 = 900 + ____ + 18

© 2018-2019 Tang Company

Name:_____

SNAKE

PACK	LEVEL	WEEK
1	D	8

Fill in each blank box in order, combining the numbers from the previous two boxes.

2	×2				÷5		×3	
		+6		+4				+4
	÷5						÷4	
×4				×4		×5		
	+0		÷2				-14	6

2	×4		-2		÷2		×3	
								-1
	÷2		-12		×5		÷2	
×5								
	-14		÷2		×4		-3	9

© 2018-2019 Tang Company

Name:_____

NUMTANGA

PACK	LEVEL	WEEK
1	D	8

In each empty box, write the matching value between adjacent cards.

$.07	10¢
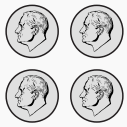	fifteen cents

$.75	30¢
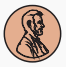	dime

$.50	15¢
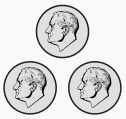	nickel

$.20	1¢
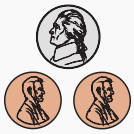	fifty cents

$.15	20¢
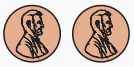	seventy five cents

$.01	2¢
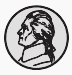	forty cents

$.10	25¢
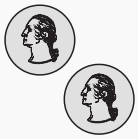	two cents

$.25	100¢
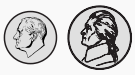	penny

$.40	50¢
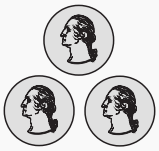	dollar

www.TANGMATH.com

© 2018-2019 Tang Company

Name:_____

KAKOOMA

PACK	LEVEL	WEEK
1	D	8

In each 6-number group, find the one number that is the product of two other numbers.
Use all 6 products to create a final puzzle, then solve for the final answer.

9	6		2	50	
70	×	27	28	×	7
63	7		4	72	
20	42			20	28
45	×	30		35	×	10
6	5			2	9
4	6		63	6	
14	×	24	48	×	9
40	48		54	50	

Final Puzzle

	+	

Final Answer

www.TANGMATH.com © 2018-2019 Tang Company

Name:_____

EQUATO

PACK	LEVEL	WEEK
1	D	8

Fill in the empty boxes to make every horizontal and vertical equation correct.
Read equations left to right and top to bottom. Use every number in the bank once.

1	2	3	4	5	6	7	8

4	×	2	+		=	9
=		×		×		−
8	+		−		=	
×		−		÷		=
3	=	9	+		−	
÷		=		=		÷
6	+	1	−		=	

www.TANGMATH.com © 2018-2019 Tang Company