Name:_____

TANGY TUESDAY

PACK	LEVEL	WEEK
1	E	4

TANGY TUESDAY PUZZLE PACK!

Fun brain puzzles that make you smarter!

© 2018-2019 Tang Company

Name:_____

DIGICROSS

PACK	LEVEL	WEEK
1	E	4

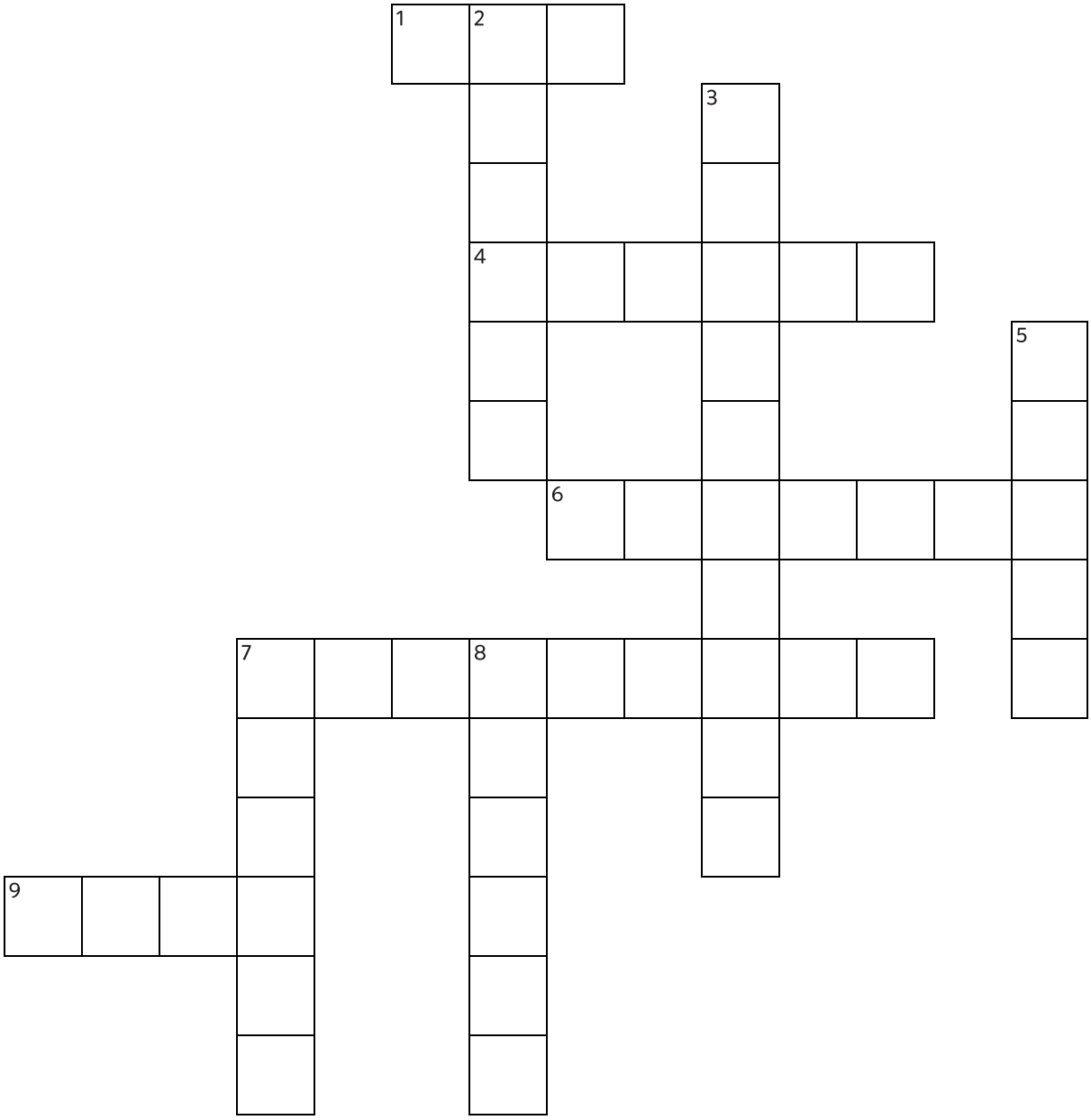

Complete the crossword by filling in a word that fits each clue.

four first fifty-two twelve hundredths ninths one fourth greater twenty

ACROSS
1. .1 is 1/10 of ____
4. 2.0 = ____ tenths
6. 6/5 x 20 is ____ than 20
7. 70 - 4 x 5 + 2
9. 264 ÷ 11 = twenty- ____

DOWN
2. 1/3 + 1/9 = 4 ____
3. .12 + .18 = 30 ____
5. 10 = 10 to the ____ power
7. 1/2 ÷ 2 = one ____
8. 1/4 x 48

 © 2018-2019 Tang Company

Name:_____

SNAKE

PACK	LEVEL	WEEK
1	E	4

Fill in each blank box in order, combining the numbers from the previous two boxes.

5	×8		-13		÷3		×3	
								+5
	÷8		+48		×3		÷4	
×8								
	-37		÷5		×3		-3	18

5	×5				÷2		×6	
		+10		-30				+26
	÷5						÷10	
×2				×8		×10		
	-2		÷2				-53	27

www.TANGMATH.com © 2018-2019 Tang Company

Name:_____

NUMTANGA

PACK	LEVEL	WEEK
1	E	4

In each empty box, write the matching value between adjacent cards.

$\frac{5}{8}$	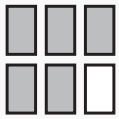
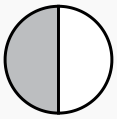	three fourths

$\frac{1}{5}$	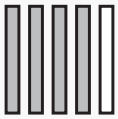
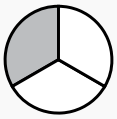	five eighths

$\frac{1}{4}$	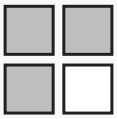
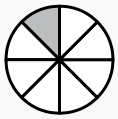	one fifth

$\frac{5}{6}$	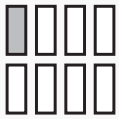
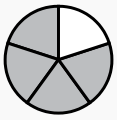	one sixth

$\frac{3}{4}$	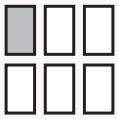
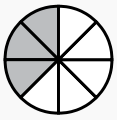	one third

$\frac{4}{5}$	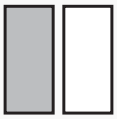
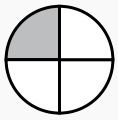	three eighths

$\frac{1}{2}$	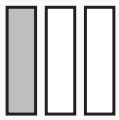
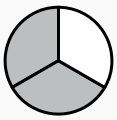	one eighth

$\frac{7}{8}$	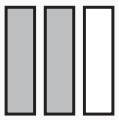
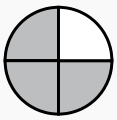	four fifths

$\frac{1}{6}$	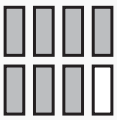
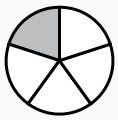	one half

www.TANGMATH.com

© 2018-2019 Tang Company

Name:_____

KAKOOMA

PACK	LEVEL	WEEK
1	E	4

In each 8-number group, find the one number that is the sum of two other numbers.
Use all 8 sums to create a final puzzle, then solve for the final answer.

6	22	2	23	8	14	20	6	24
17	+	9	17	+	10	7	+	3
14	25	7	1	5	16	10	2	19
22	11	19				21	9	8
5	+	21				7	+	3
25	13	18				19	25	13
1	25	3	7	25	8	2	5	23
10	+	6	13	+	4	1	+	14
5	12	21	9	24	10	20	4	8

Final Puzzle

	+	

Final Answer

www.TANGMATH.com © 2018-2019 Tang Company

Name:_____

EQUATO

PACK	LEVEL	WEEK
1	E	4

Fill in the empty boxes to make every horizontal and vertical equation correct.
Read equations left to right and top to bottom. Use every number in the bank once.

1 2 3 4 5 6 7 8 9

5	+	3	÷	6	×		=	
−		×		=		+		=
2	×		+	9	−		=	3
+		+		+		−		×
1	×	7	=		−	6	+	4
+		−		−		=		÷
	×		−	8	÷	2	=	
=		=		−		×		+
9	+	8	−	4	×		=	5

© 2018-2019 Tang Company