Name:_____

TANGY TUESDAY

PACK	LEVEL	WEEK
1	K	4

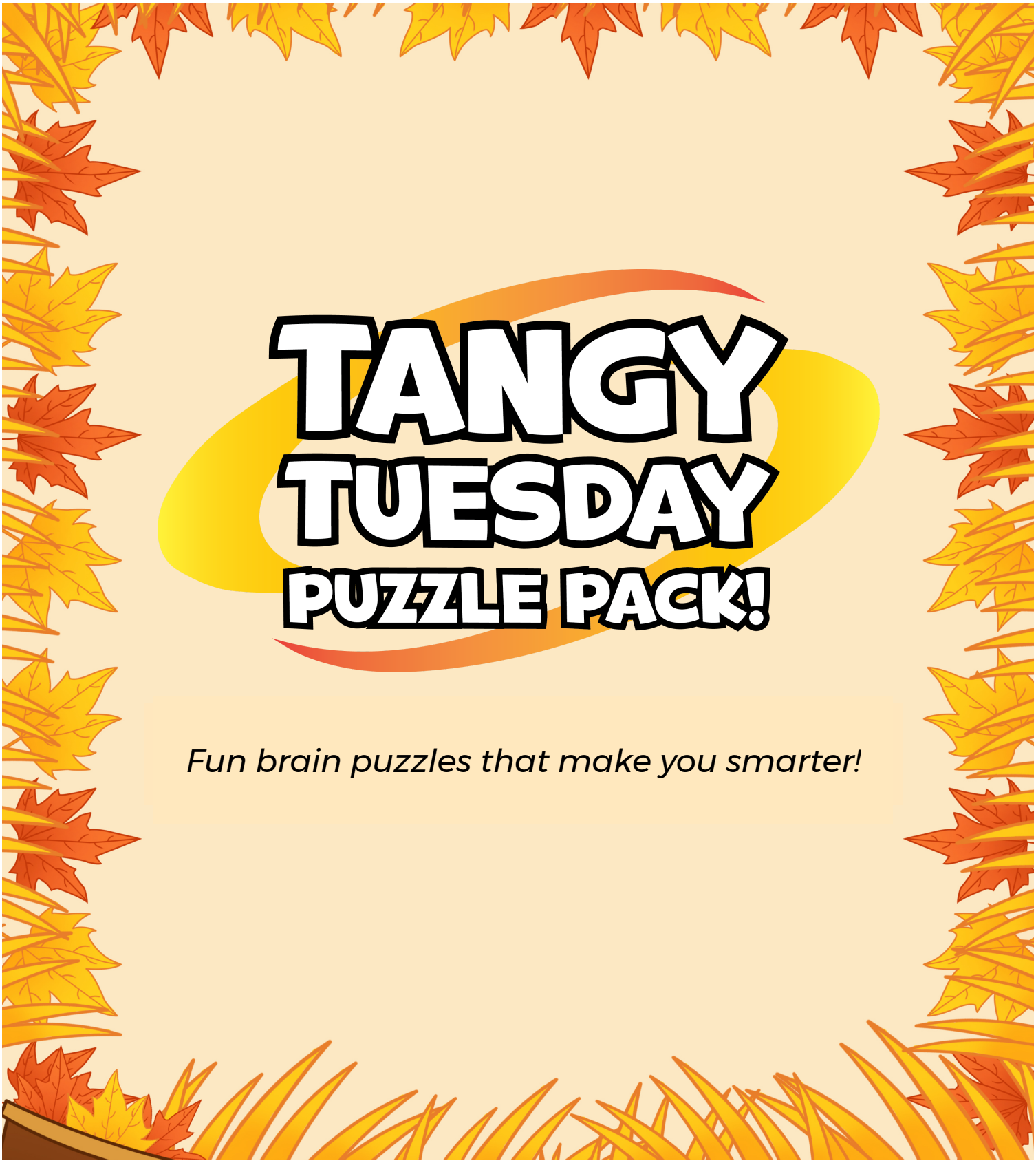

 © 2018-2019 Tang Company

Name:_____

DIGICROSS

PACK	LEVEL	WEEK
1	K	4

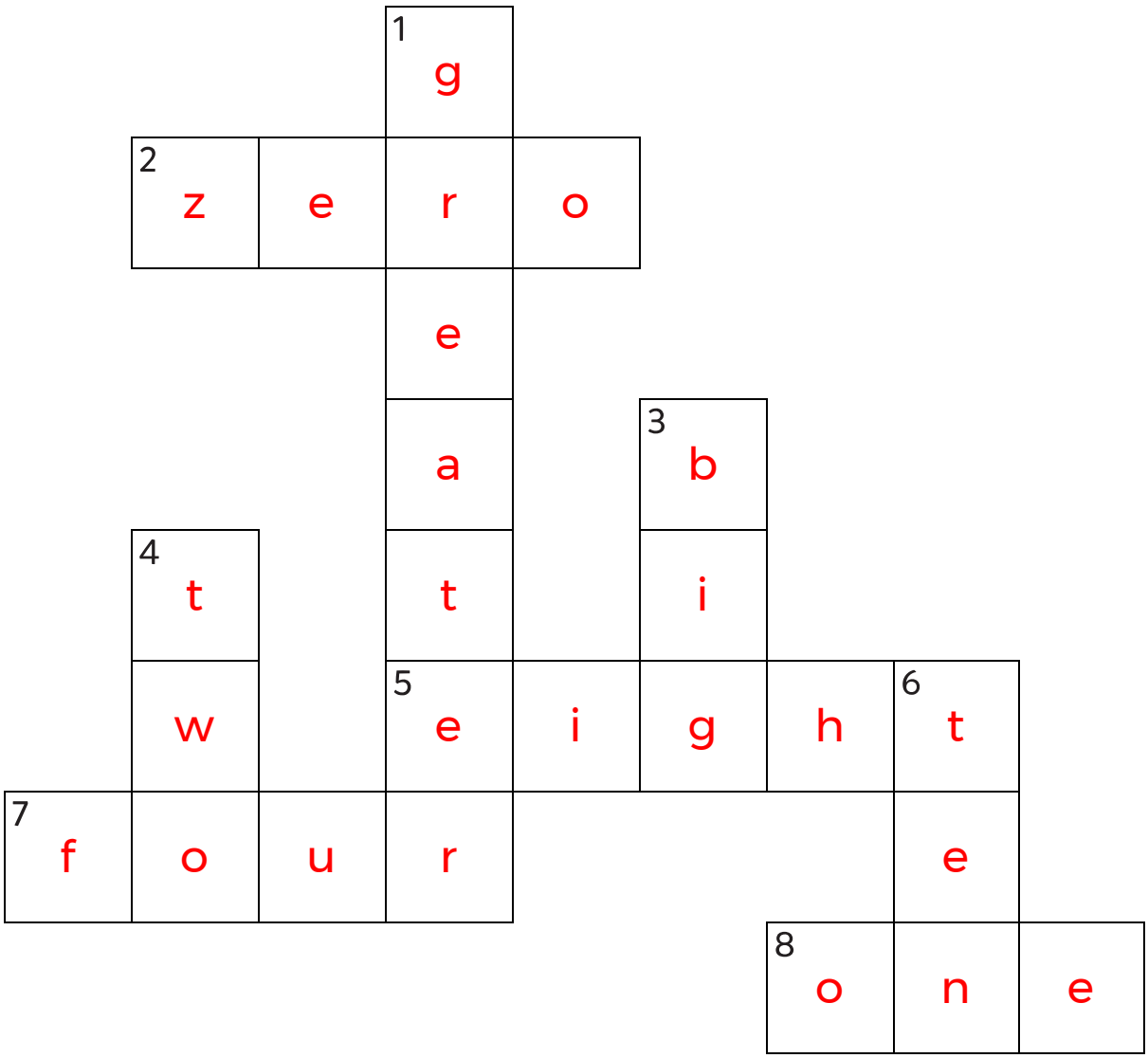

Complete the crossword by filling in a word that fits each clue.

zero four two greater ten one eight big

ACROSS
2. 0
5. two plus ____ makes ten
7. a rectangle has ____ sides
8. ____ 2, 3, 4, 5

DOWN
1. 3 is ____ than 2
3. the opposite of small
4. 1 less than 3
6. 5 + 5

© 2018-2019 Tang Company

Name:_____

SNAKE

PACK	LEVEL	WEEK
1	K	4

Fill in each blank box in order, combining the numbers from the previous two boxes.

4		5	-3	2		1	+4	5
-3		+1		+2		-4		-3
1		4		4		5		2
+2		+2		+1		+1		+1
3	-1	2		5	-1	4		3

1	+3	4	-3	1	+3	4	-3	1
								+3
3	+1	2	-2	4	+2	2	-2	4
+2								
5	-2	3	+2	5	-3	2	+3	5

www.TANGMATH.com © 2018-2019 Tang Company

Name:_____

NUMTANGA

PACK	LEVEL	WEEK
1	K	4

In each empty box, write the matching value between adjacent cards.

1	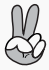
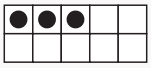	ten

10

4	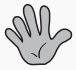
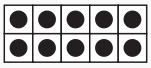	six

6

15	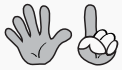
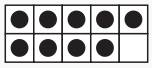	three

3

4

15

0	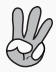
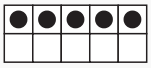	seven

0

2	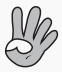
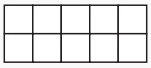	nine

2

5	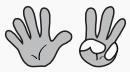
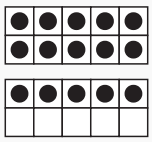	two

7

9

8

7	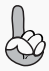
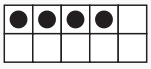	fifteen

1

20	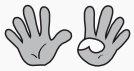
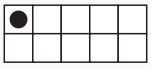	five

20

3	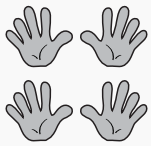
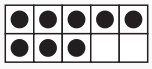	four

www.TANGMATH.com

© 2018-2019 Tang Company

Name:_____

KAKOOMA

PACK	LEVEL	WEEK
1	K	4

In each 4-number group, find the one number that is the sum of two other numbers.
Use all 4 sums to create a final puzzle, then solve for the final answer.

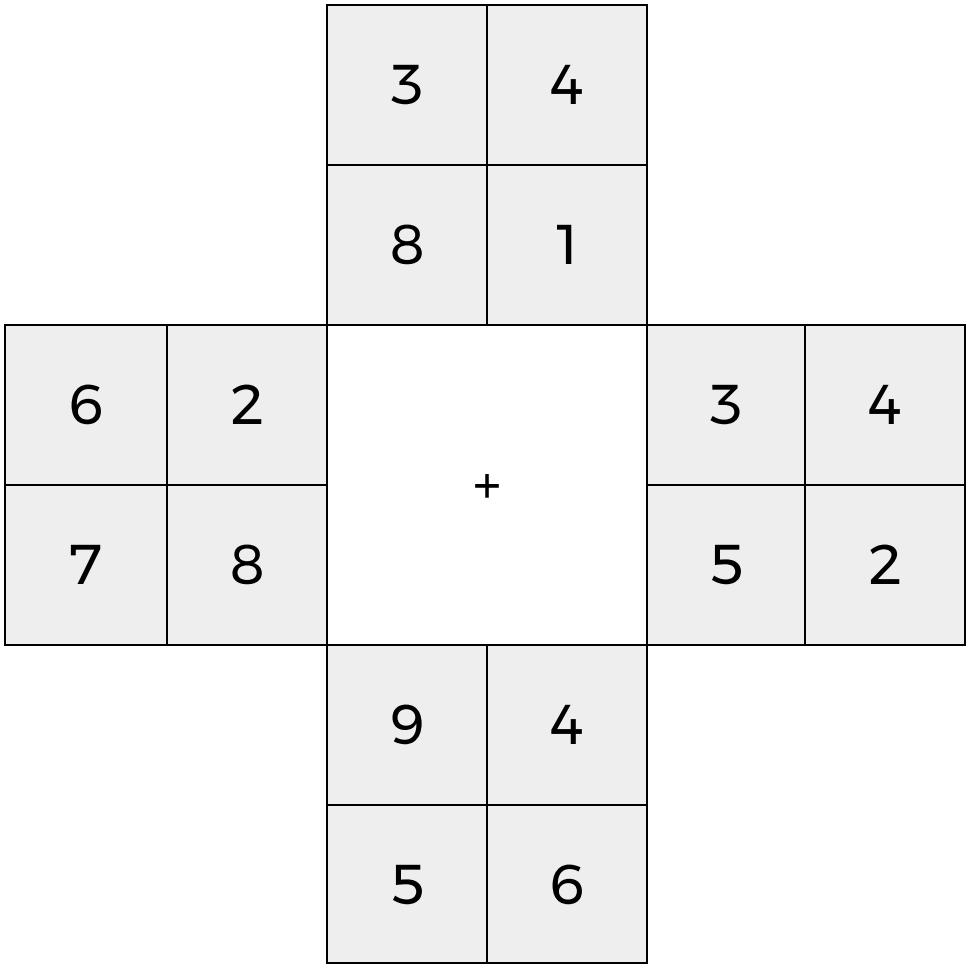

Final Puzzle

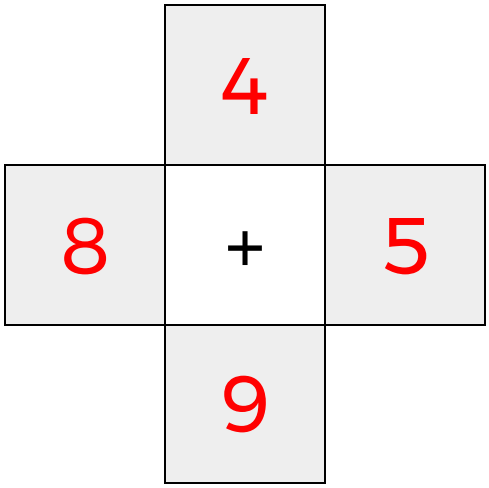

Final Answer

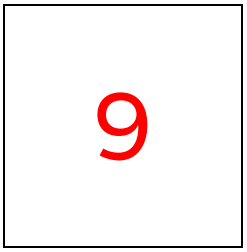

www.TANGMATH.com
© 2018-2019 Tang Company

Name:_____

EQUATO

PACK	LEVEL	WEEK
1	K	4

Fill in the empty boxes to make every horizontal and vertical equation correct.
Read equations left to right and top to bottom. Use every number in the bank once.

1	2	3	4	5
5	−	4	=	1
−		−		=
2	+	3	=	5
=		=		−
3	+	1	=	4

www.TANGMATH.com © 2018-2019 Tang Company