Name:_____

TANGY TUESDAY

PACK	LEVEL	WEEK
1	K	7

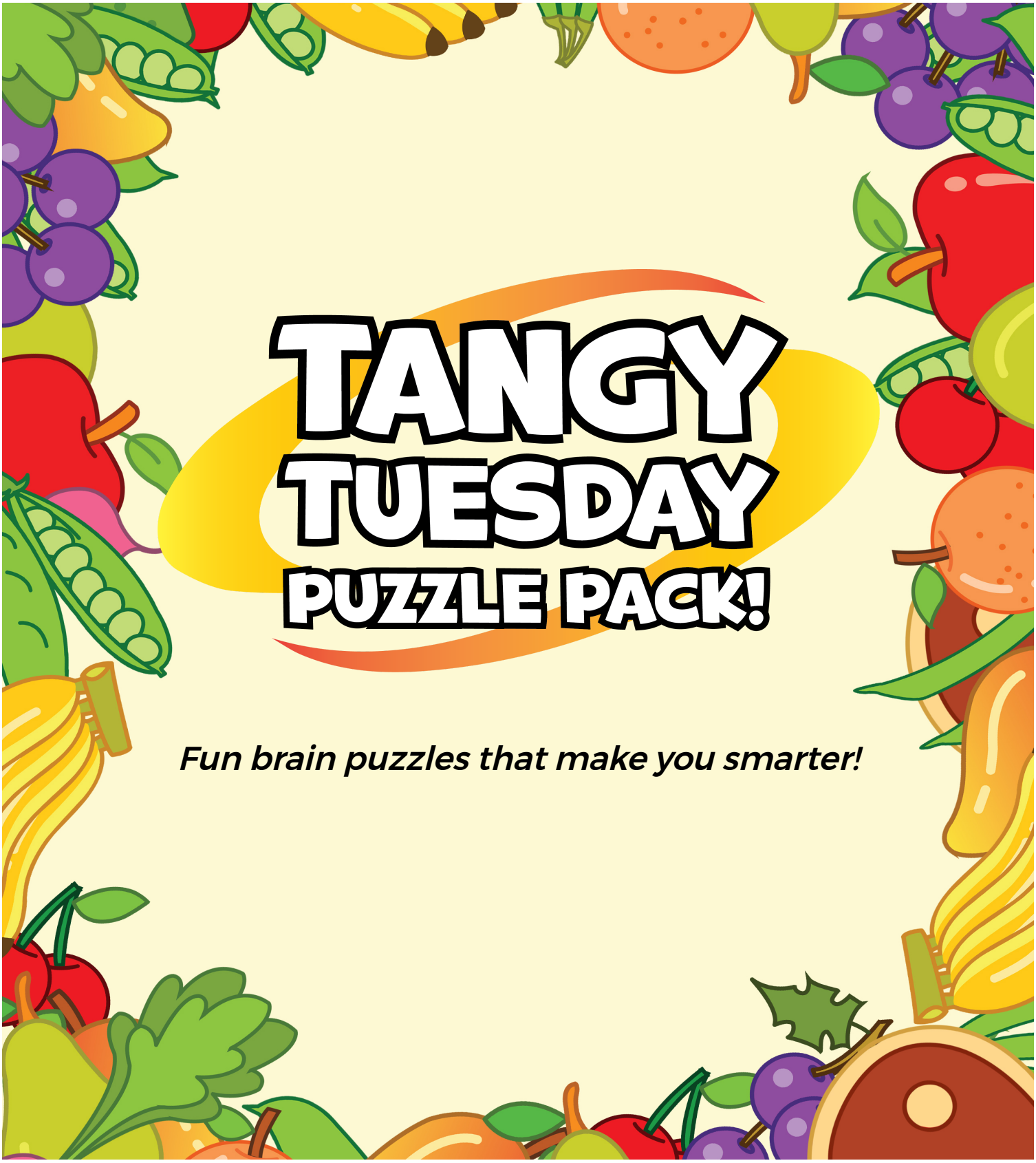

 © 2018-2019 Tang Company

Name:_____

DIGICROSS

PACK	LEVEL	WEEK
1	K	7

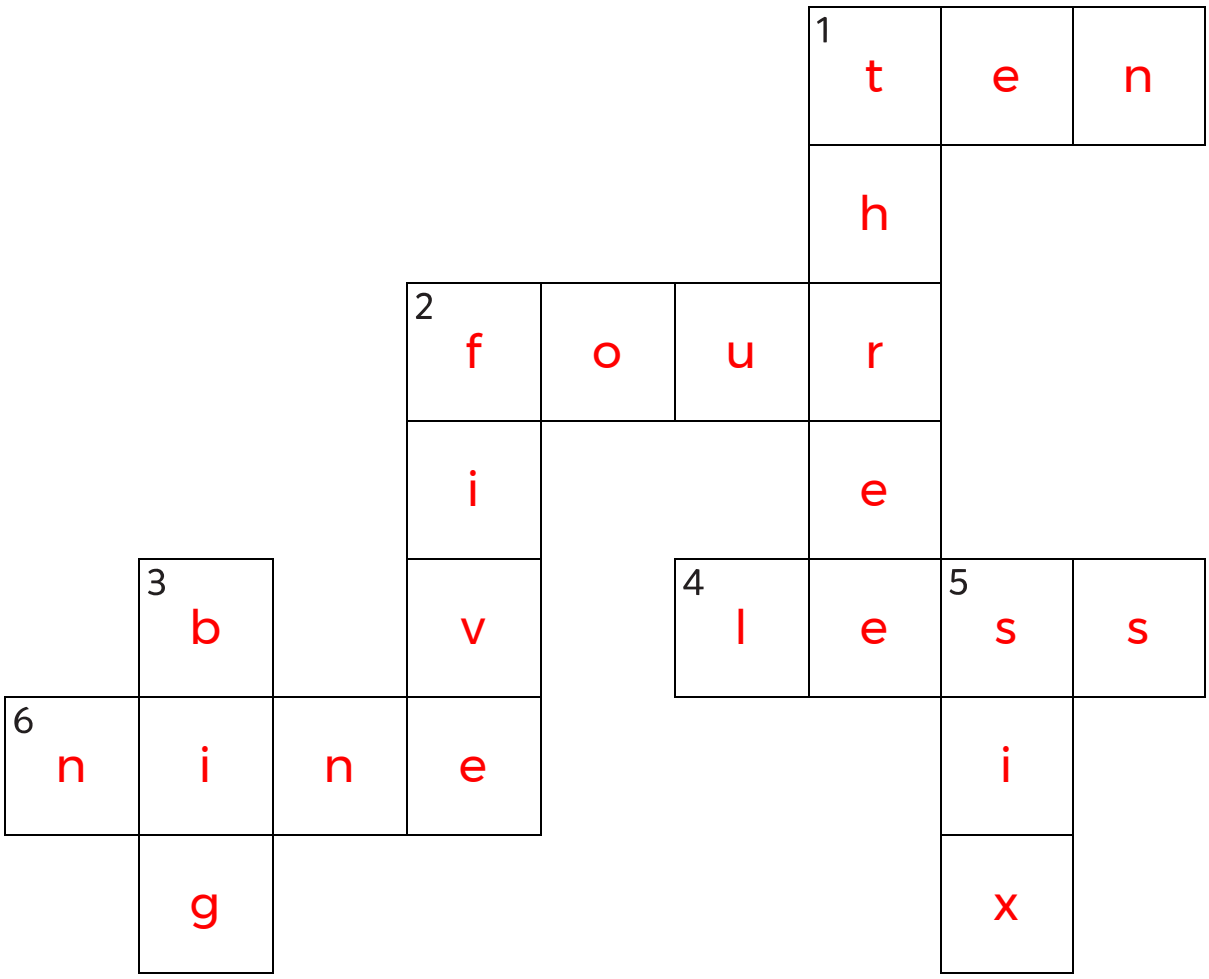

Complete the crossword by filling in a word that fits each clue.

three less six nine five four ten big

ACROSS
1. 5 + 5
2. 1 more than 3
4. 3 is ____ than 4
6. one plus ____ makes ten

DOWN
1. 1, 2, ____ , 4, 5
2. 5
3. the opposite of small
5. a hexagon has ____ sides

© 2018-2019 Tang Company

Name:_____

SNAKE

PACK	LEVEL	WEEK
1	K	7

Fill in each blank box in order, combining the numbers from the previous two boxes.

1	+3	4	-2	2	+1	3	-2	1
								+3
4	-3	1	+2	3	+1	4		4
+2								-3
2	-1	3	-1	4	+2	2	+1	1

4	-1	3		4	-1	3	-2	1
		-1		-1				+2
3	+1	2		5		1	-2	3
-2				+2		+3		
1	+4	5	-2	3		4	-2	2

www.TANGMATH.com © 2018-2019 Tang Company

Name:_____

NUMTANGA

PACK	LEVEL	WEEK
1	K	7

In each empty box, write the matching value between adjacent cards.

8	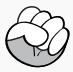
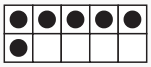	one

0

6

2	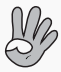
	nine

4

2

7	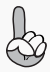
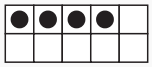	fifteen

7

15	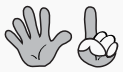
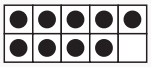	three

3

15

1	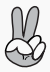
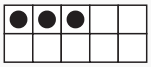	ten

10

1

9	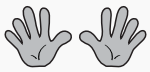
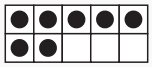	eight

8

5	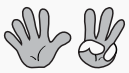
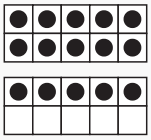	two

5

20	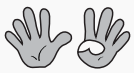
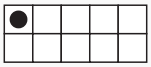	five

20

3	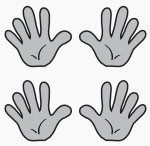
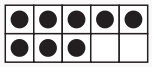	four

www.TANGMATH.com

© 2018-2019 Tang Company

Name:_____

KAKOOMA

PACK	LEVEL	WEEK
1	K	7

In each 4-number group, find the one number that is the sum of two other numbers.
Use all 4 sums to create a final puzzle, then solve for the final answer.

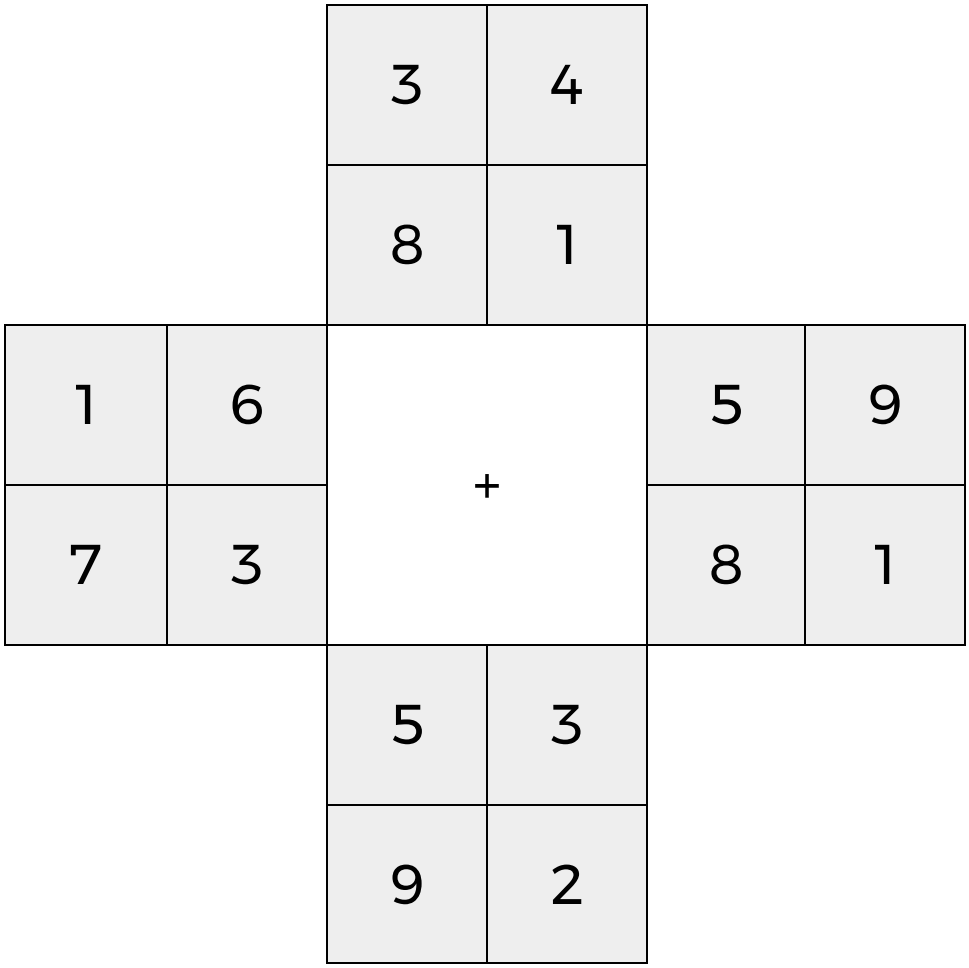

Final Puzzle

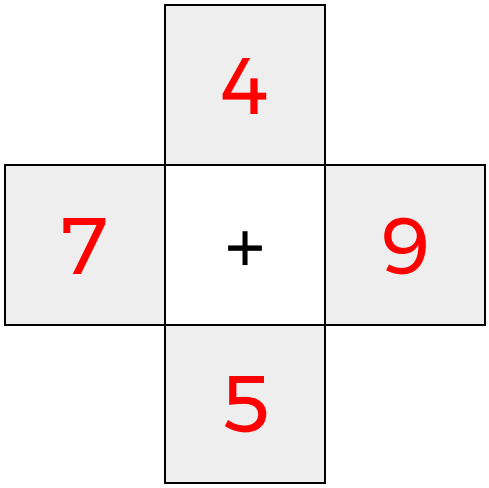

Final Answer

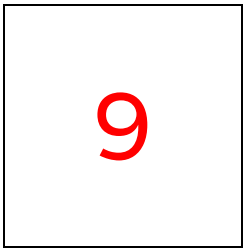

www.TANGMATH.com
© 2018-2019 Tang Company

Name:_____

EQUATO

PACK	LEVEL	WEEK
1	K	7

Fill in the empty boxes to make every horizontal and vertical equation correct.
Read equations left to right and top to bottom. Use every number in the bank once.

1 2 3 4 5

1	=	5	−	4
+		−		+
2	=	3	−	1
=		=		=
3	+	2	=	5

www.TANGMATH.com © 2018-2019 Tang Company