Name:_____

TANGY TUESDAY

PACK	LEVEL	WEEK
1	K	11

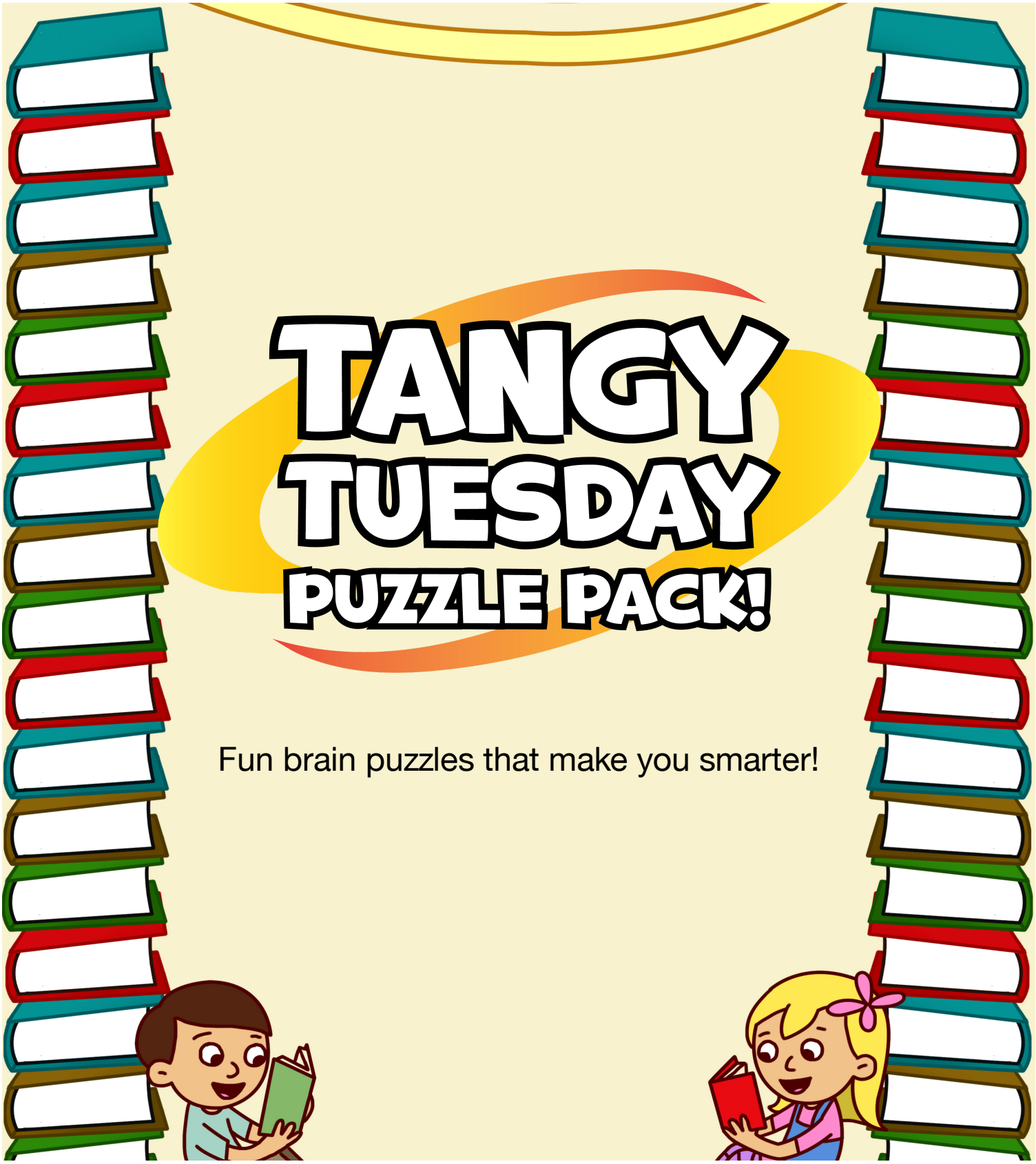

www.TANGMATH.com

© 2018-2019 Tang Company

Name:_____

DIGICROSS

PACK	LEVEL	WEEK
1	K	11

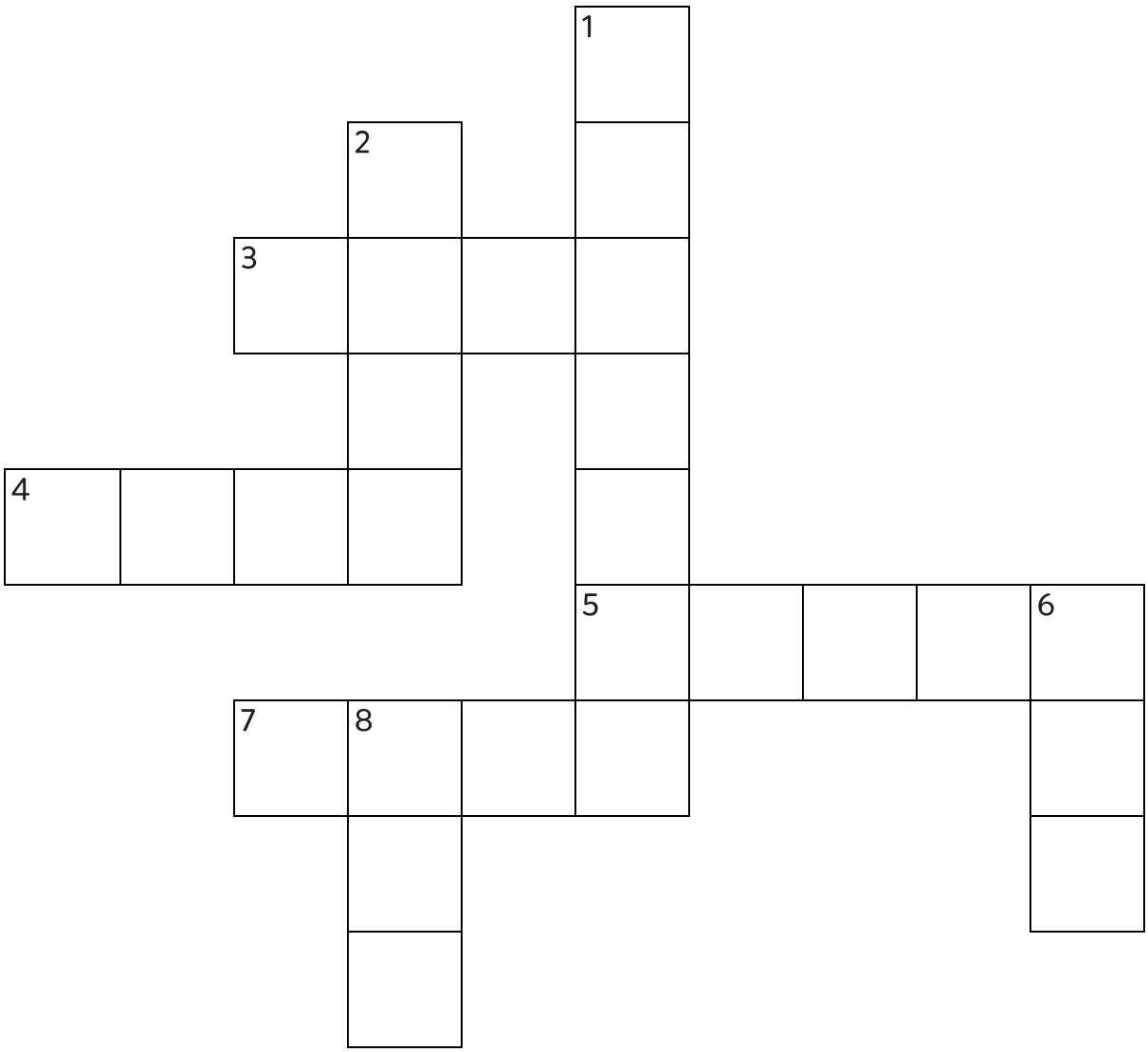

Complete the crossword by filling in a word that fits each clue.

greater one more two nine eight four five

ACROSS
3. 5
4. the opposite of less
5. 4 + 4
7. a rectangle has ____ sides

DOWN
1. 3 is ____ than 2
2. one plus ____ makes ten
6. 1 less than 3
8. ____ 2, 3, 4, 5

www.TANGMATH.com
© 2018-2019 Tang Company

Name:_____

SNAKE

PACK	LEVEL	WEEK
1	K	11

Fill in each blank box in order, combining the numbers from the previous two boxes.

4	-2		+1		+5		-6	
								+1
	+1		-5		+1		+3	
+4								
	-4		+2		+3		-3	5

7			-2				+4	
-2		-5		+7		-1		-2
+3		+7		-2		-6		-2
	-7				+2			1

www.TANGMATH.com

© 2018-2019 Tang Company

Name:_____

NUMTANGA

PACK	LEVEL	WEEK
1	K	11

In each empty box, write the matching value between adjacent cards.

7	
	fifteen

2	
	nine

0	
	seven

5	
	two

20	
	five

6	
	twenty

9	
	eight

1	
	ten

15	
	three

WWW.TANGMATH.com

© 2018-2019 Tang Company

Name:_____

KAKOOMA

PACK	LEVEL	WEEK
1	K	11

In each 4-number group, find the one number that is the sum of two other numbers.
Use all 4 sums to create a final puzzle, then solve for the final answer.

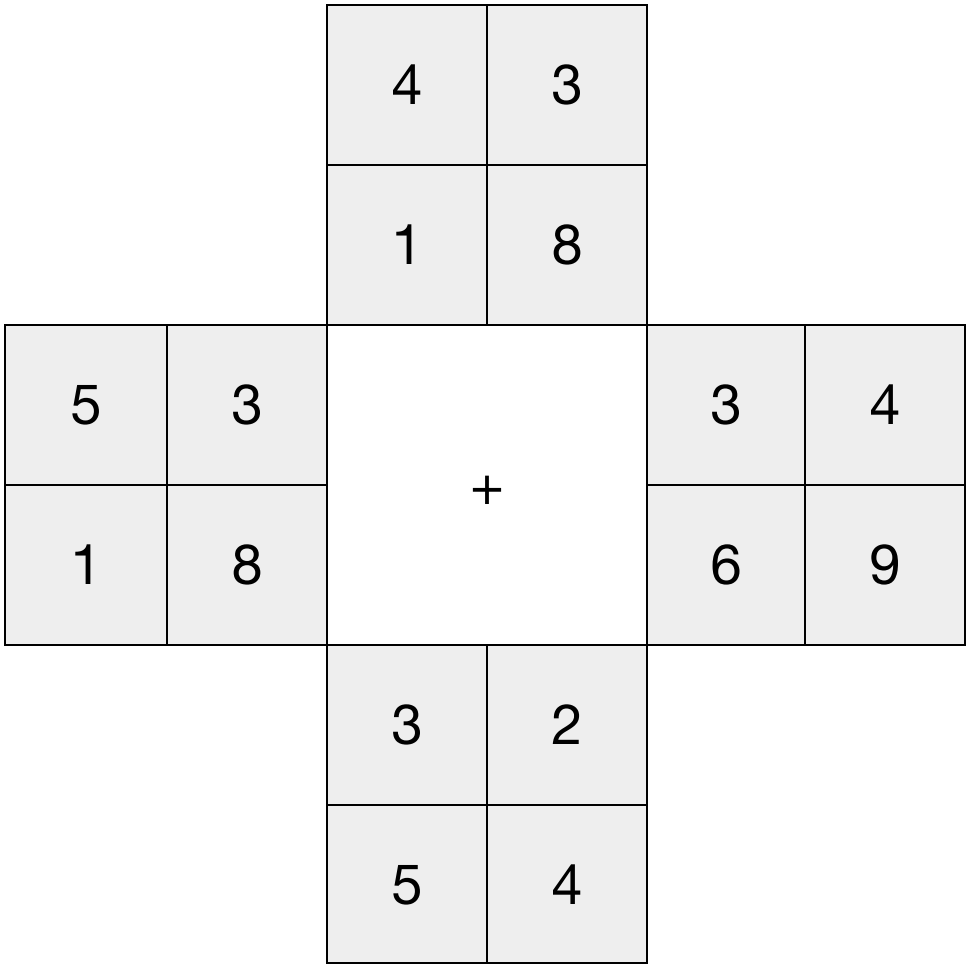

Final Puzzle

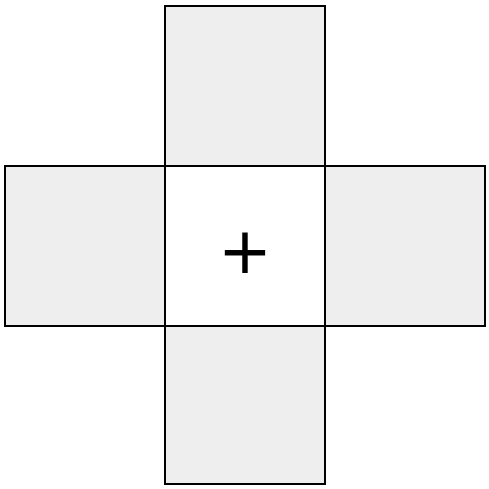

Final Answer

www.TANGMATH.com

© 2018-2019 Tang Company

Name:_____

EQUATO

PACK	LEVEL	WEEK
1	K	11

Fill in the empty boxes to make every horizontal and vertical equation correct.
Read equations left to right and top to bottom. Use every number in the bank once.

1	2	3	4	5

	=	3	−	
+		=		+
	=		−	1
=		−		=
5	−	2	=	

www.TANGMATH.com
© 2018-2019 Tang Company