Name:_____

TANGY TUESDAY

PACK	LEVEL	WEEK
1	K	1

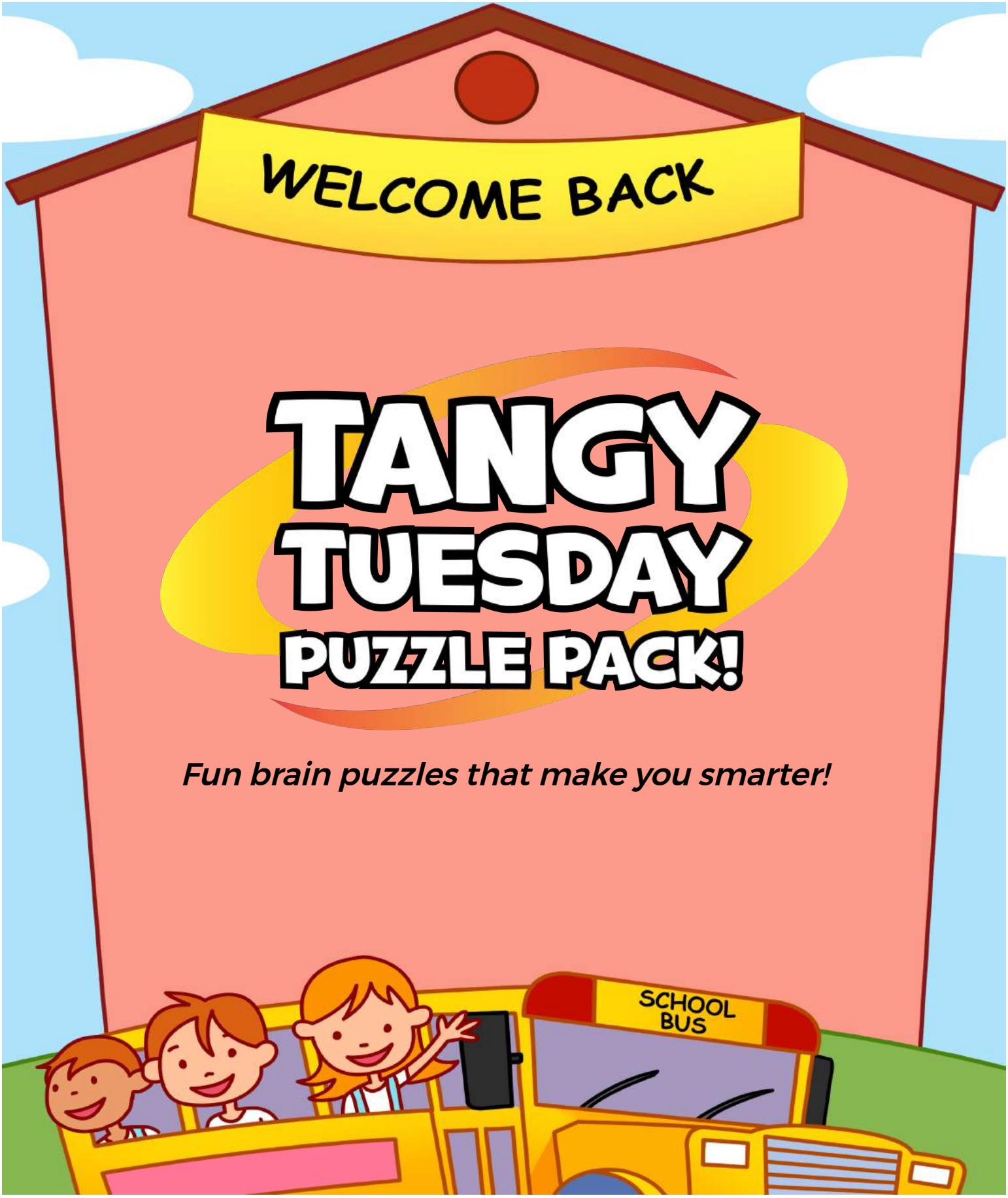

Name:_____

DIGICROSS

PACK	LEVEL	WEEK
1	K	1

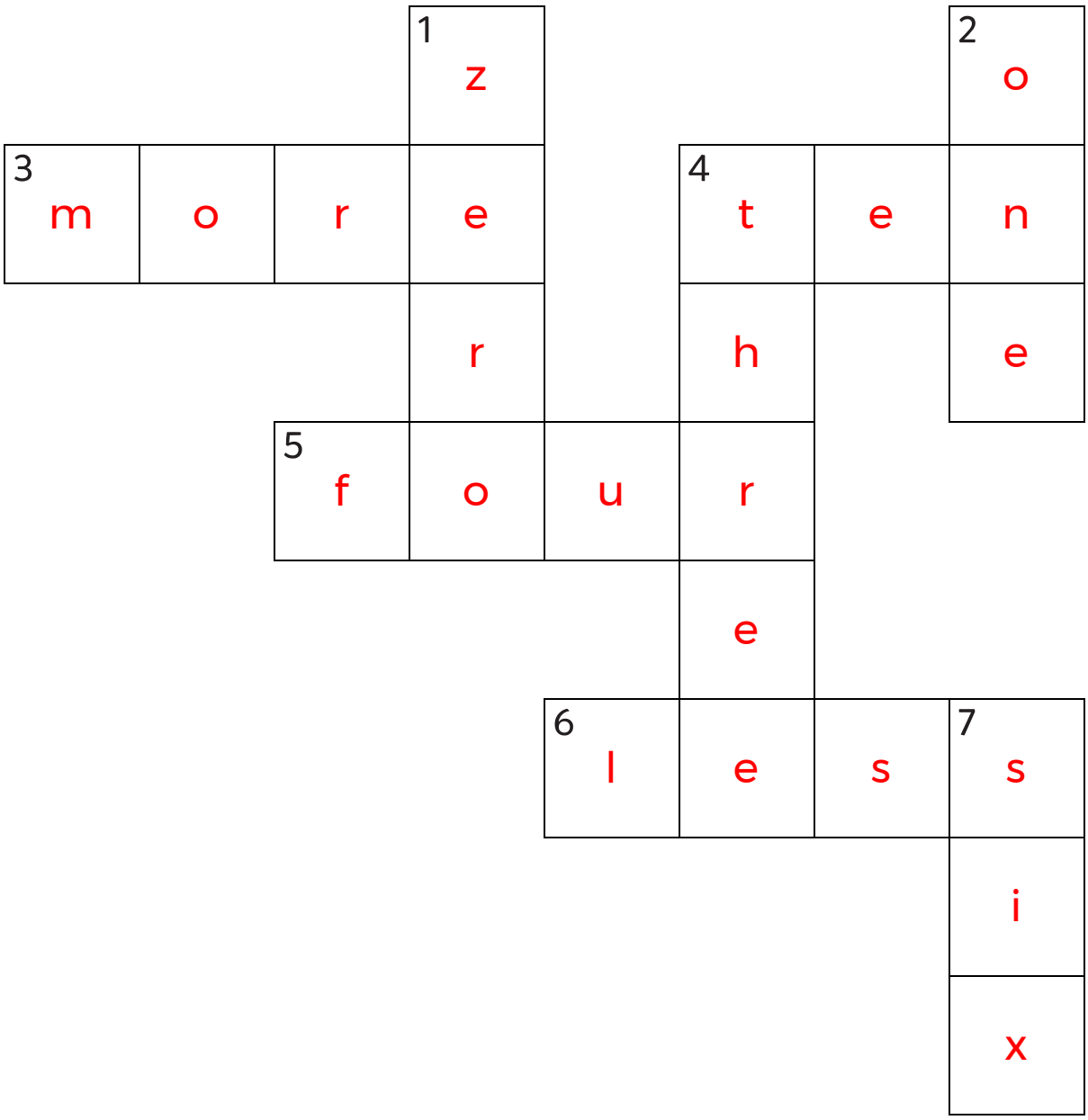

Complete the crossword by filling in a word that fits each clue.

six zero four less more one three ten

ACROSS
3. the opposite of less
4. 5 + 5
5. 1 more than 3
6. 4 is ____ than 5

DOWN
1. 0
2. ____ 2, 3, 4, 5
4. a triangle has ____ sides
7. four plus ____ makes ten

© 2018-2019 Tang Company

Name:_____

SNAKE

PACK	LEVEL	WEEK
1	K	1

Fill in each blank box in order, combining the numbers from the previous two boxes.

1	+3	4	-1	3	+2	5	-2	3
								+2
1	-2	3	-2	5	+3	2	-3	5
+2								
3	+2	5	-3	2	+3	5	-2	3

3	+1	4		1	+1	2	+3	5
		+1		-4				-1
1	-4	5		5		5	+1	4
+3				+3		-2		
4	+1	5	-3	2		3	-1	2

www.TANGMATH.com © 2018-2019 Tang Company

Name:_____

NUMTANGA

PACK	LEVEL	WEEK
1	K	1

In each empty box, write the matching value between adjacent cards.

0	
	seven

3

15	
	three

9

2	
	nine

5

15

2

4	
	six

10

10	
	zero

20

6	
	twenty

4

0

7

7	
	fifteen

1

8	
	one

8

9	
	eight

www.TANGMATH.com

© 2018-2019 Tang Company

Name:_____

KAKOOMA

PACK	LEVEL	WEEK
1	K	1

In each 4-number group, find the one number that is the sum of two other numbers.
Use all 4 sums to create a final puzzle, then solve for the final answer.

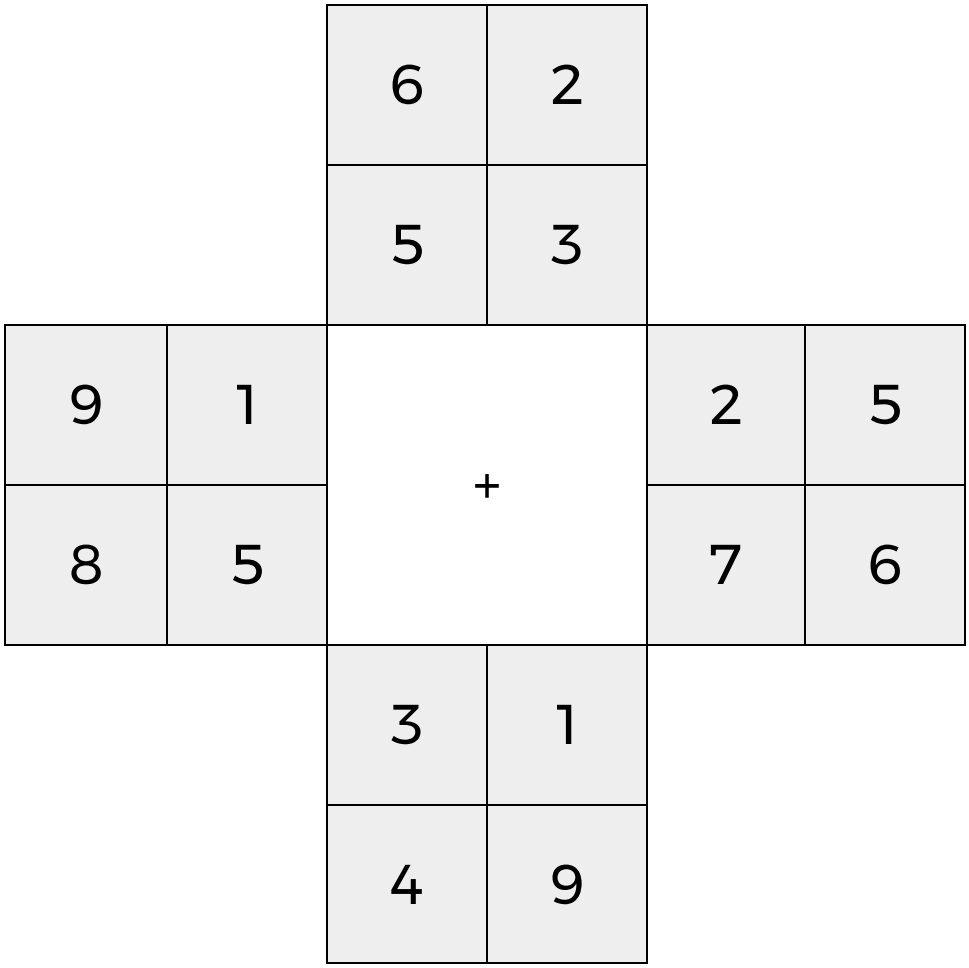

Final Puzzle

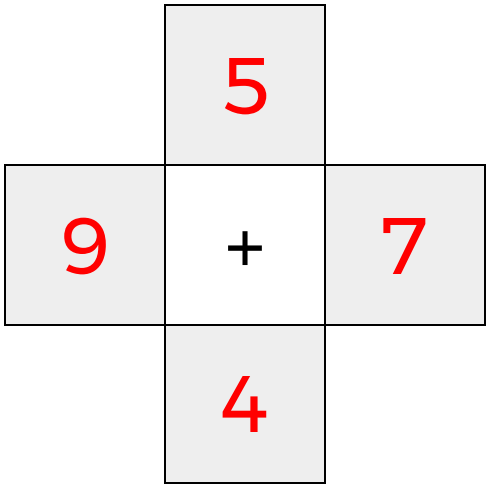

Final Answer

9

www.TANGMATH.com
© 2018-2019 Tang Company

Name:_____

EQUATO

PACK	LEVEL	WEEK
1	K	1

Fill in the empty boxes to make every horizontal and vertical equation correct.
Read equations left to right and top to bottom. Use every number in the bank once.

1 2 3 4 5

3	=	5	–	2
+		–		=
1	+	4	=	5
=		=		–
4	–	1	=	3

www.TANGMATH.com © 2018-2019 Tang Company