Name:_____

# TANGY TUESDAY

| PACK | LEVEL | WEEK |
|---|---|---|
| 1 | K | 3 |

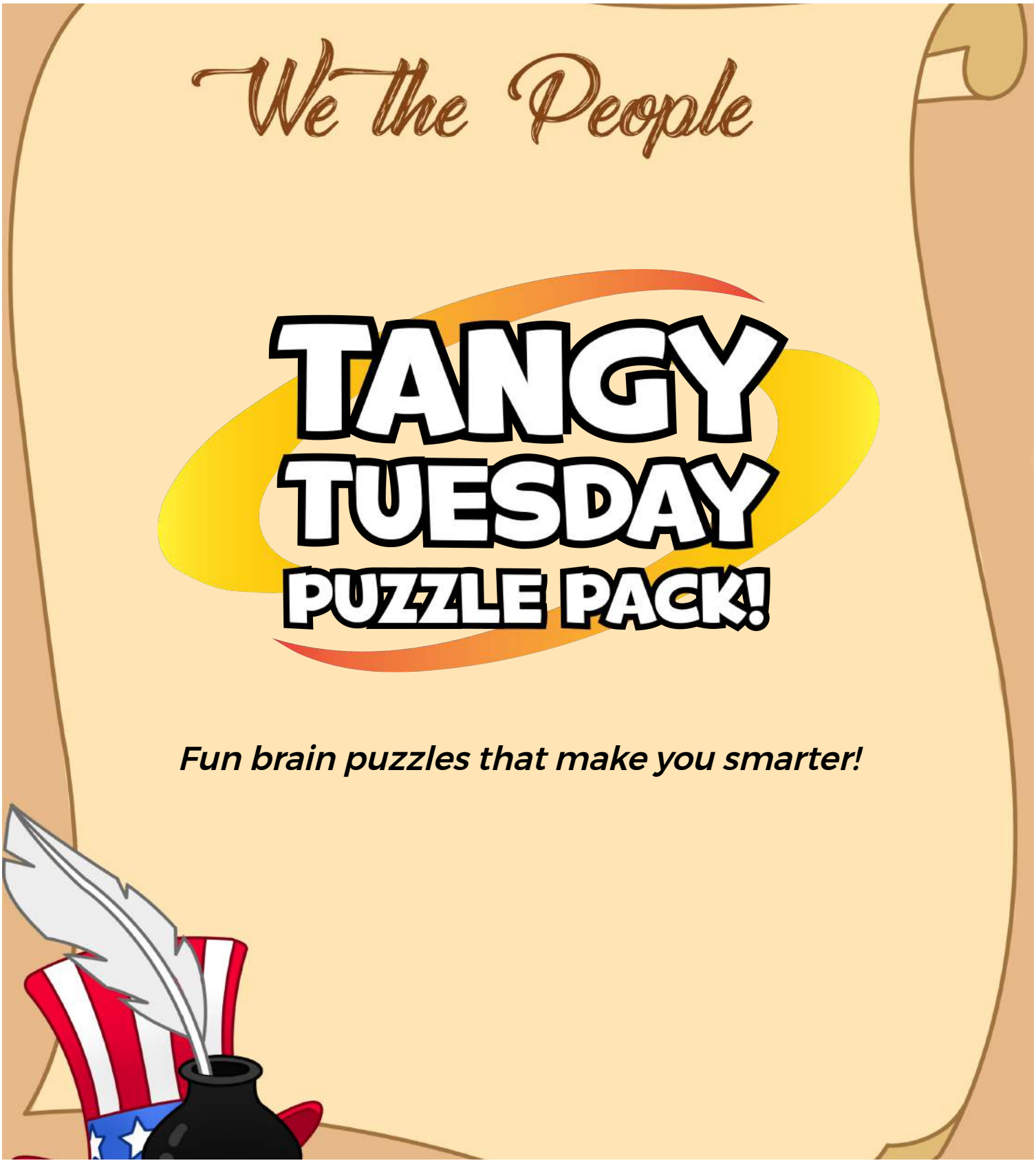


 © 2018-2019 Tang Company

Name:_____

# DIGICROSS

| PACK | LEVEL | WEEK |
|---|---|---|
| 1 | K | 3 |

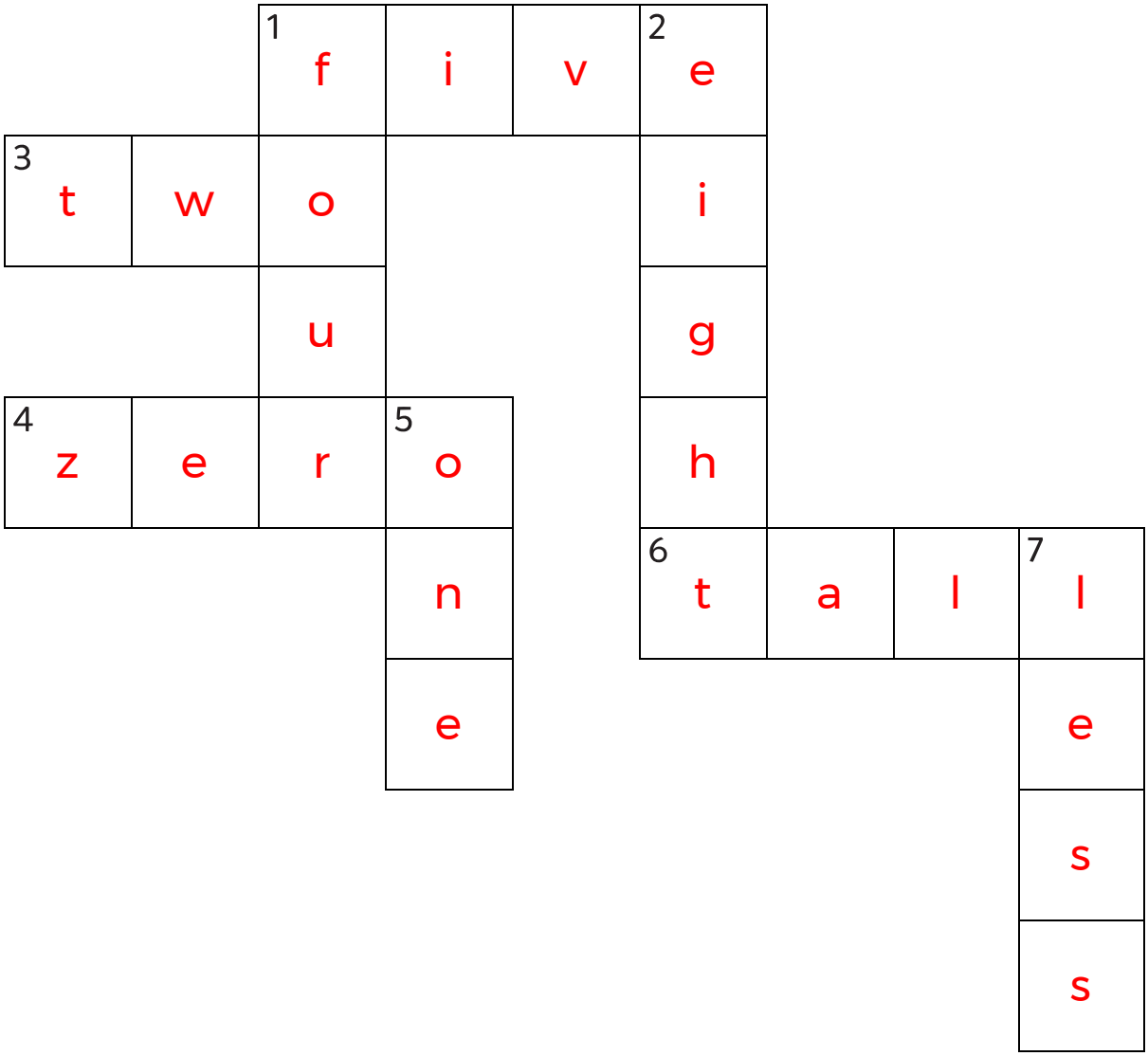

Complete the crossword by filling in a word that fits each clue.

less four two eight one tall zero five

ACROSS
1. 2, 3, 4, ____ , 6
3. 1 + 1
4. 0
6. the opposite of short

DOWN
1. a square has ____ sides
2. two plus ____ makes ten
5. 1 more than 0
7. 3 is ____ than 4


© 2018-2019 Tang Company

Name:_____

# SNAKE

| PACK | LEVEL | WEEK |
|---|---|---|
| 1 | K | 3 |

Fill in each blank box in order, combining the numbers from the previous two boxes.

| | | | | | | | | |
|---|---|---|---|---|---|---|---|---|
| 1 | +2 | 3 | | 4 | -1 | 3 | +2 | 5 |
| | | +1 | | +2 | | | | -2 |
| 3 | -1 | 4 | | 2 | | 5 | +2 | 3 |
| +2 | | | | -2 | | -1 | | |
| 5 | -4 | 1 | +3 | 4 | | 4 | -1 | 3 |

| | | | | | | | | |
|---|---|---|---|---|---|---|---|---|
| 4 | -2 | 2 | +3 | 5 | -4 | 1 | +3 | 4 |
| | | | | | | | | +1 |
| 3 | -2 | 1 | +4 | 5 | -4 | 1 | | 5 |
| +2 | | | | | | | | -4 |
| 1 | -4 | 5 | +3 | 2 | -3 | 5 | +4 | 1 |


© 2018-2019 Tang Company

Name:_____

# NUMTANGA

| PACK | LEVEL | WEEK |
|---|---|---|
| 1 | K | 3 |

In each empty box, write the matching value between adjacent cards.

| | | | | | | | | |
|---|---|---|---|---|---|---|---|---|
| 15 | | 15 | 5 | | 5 | 0 | | |
| | three | | | two | | | seven | |
| | 3 | | | 2 | | | 7 | |
| 3 | | 4 | 2 | | 9 | 9 | | |
| | four | | | nine | | | eight | |
| | 20 | | | 0 | | | 10 | |
| 6 | | 6 | 8 | | 1 | 1 | | |
| | twenty | | | one | | | ten | |



www.TANGMATH.com

© 2018-2019 Tang Company

Name:_____

# KAKOOMA

| PACK | LEVEL | WEEK |
|---|---|---|
| 1 | K | 3 |

In each 4-number group, find the one number that is the sum of two other numbers.
Use all 4 sums to create a final puzzle, then solve for the final answer.

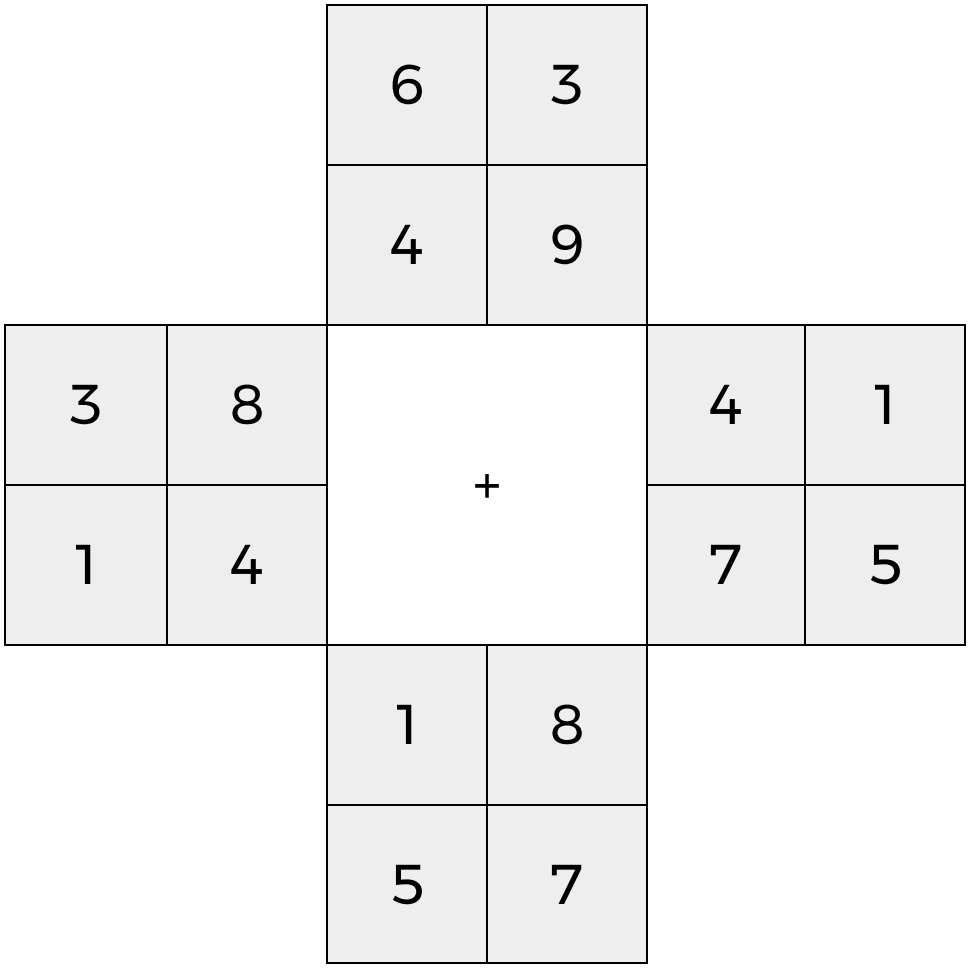


Final Puzzle

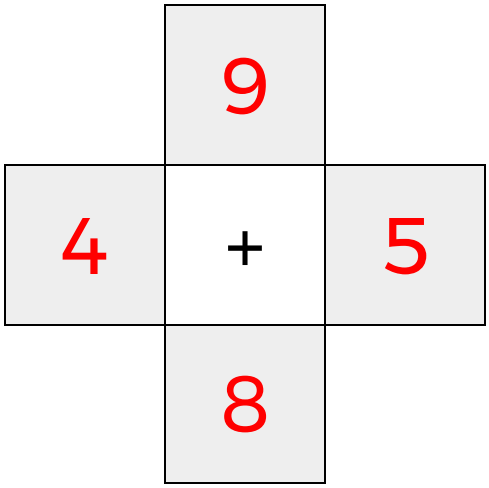


Final Answer

9


www.TANGMATH.com
© 2018-2019 Tang Company

Name:_____

# EQUATO

| PACK | LEVEL | WEEK |
|---|---|---|
| 1 | K | 3 |

Fill in the empty boxes to make every horizontal and vertical equation correct.
Read equations left to right and top to bottom. Use every number in the bank once.

| 1 | 2 | 3 | 4 | 5 |
|---|---|---|---|---|

| | | | | |
|---|---|---|---|---|
| 2 | = | 5 | – | 3 |
| + | | – | | = |
| 1 | + | 4 | = | 5 |
| = | | = | | – |
| 3 | – | 1 | = | 2 |


www.TANGMATH.com © 2018-2019 Tang Company