Name:_____

TANGY TUESDAY

PACK	LEVEL	WEEK
1	K	8

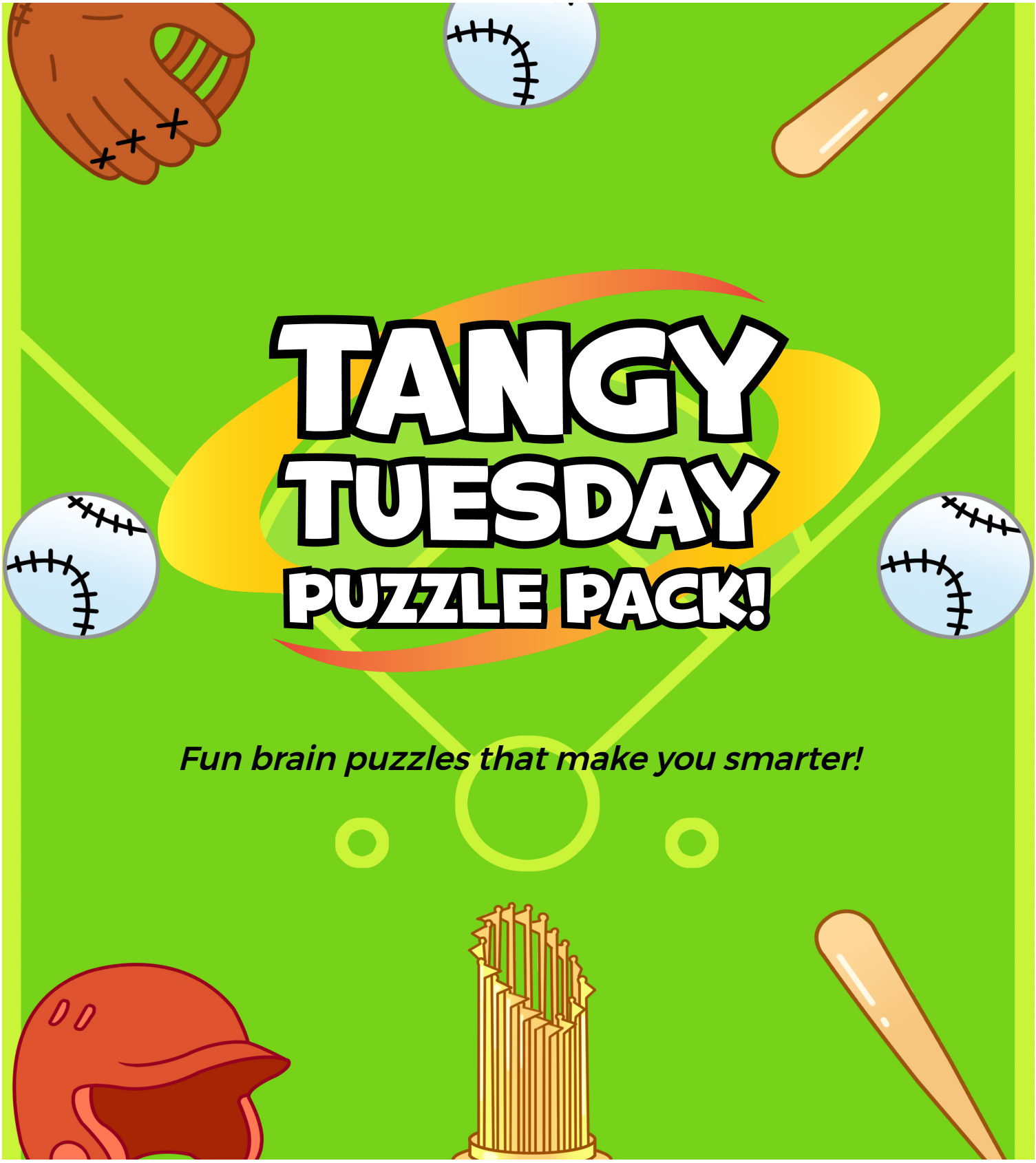

 © 2018-2019 Tang Company

Name:_____

DIGICROSS

PACK	LEVEL	WEEK
1	K	8

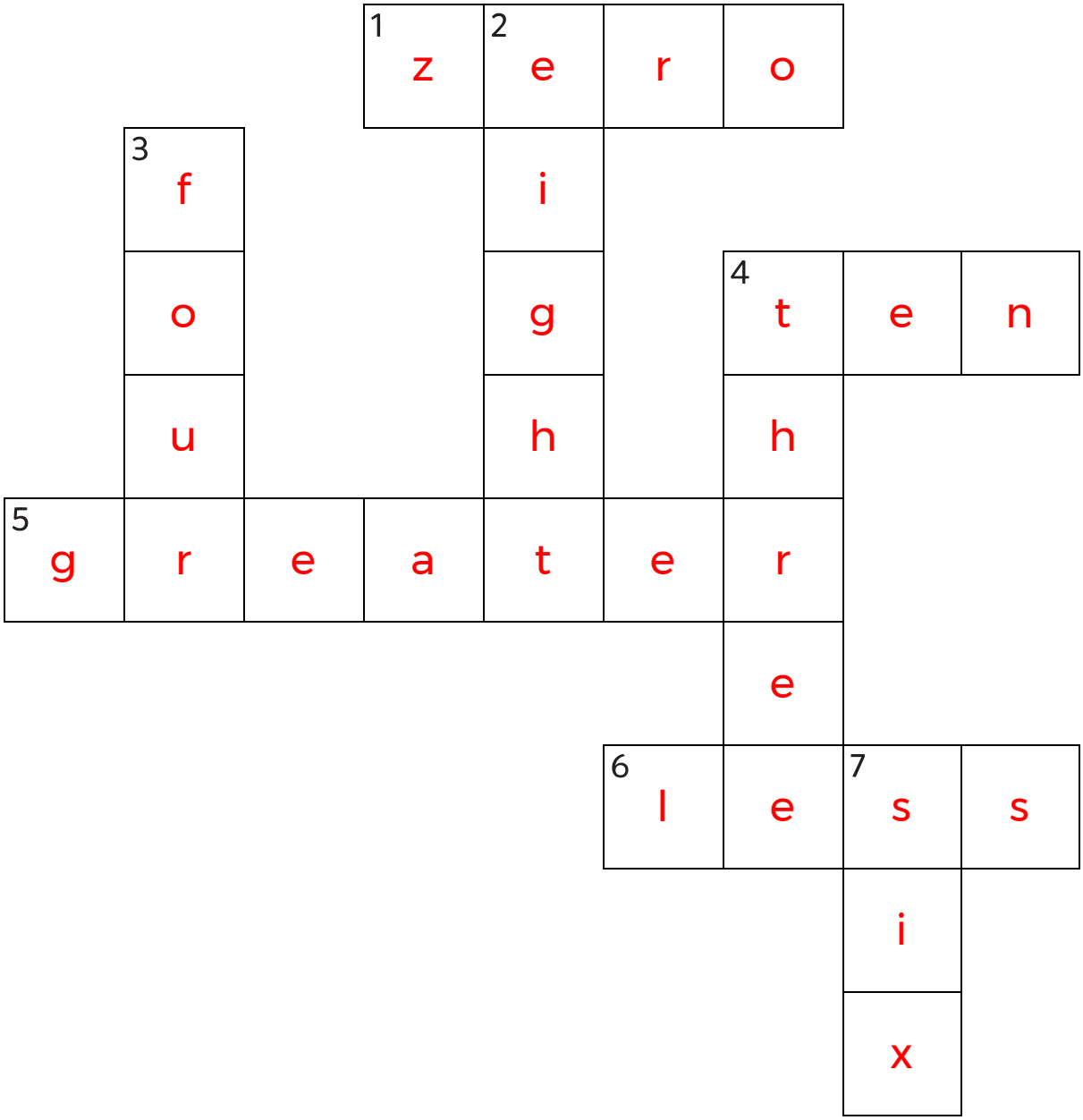

Complete the crossword by filling in a word that fits each clue.

four less ten eight zero six three greater

ACROSS
1. 0
4. five plus five makes ____
5. 5 is ____ than 4
6. the opposite of more

DOWN
2. 4 + 4
3. 1 more than 3
4. 1, 2, ____ , 4, 5
7. a hexagon has ____ sides

 © 2018-2019 Tang Company

Name:_____

SNAKE

PACK	LEVEL	WEEK
1	K	8

Fill in each blank box in order, combining the numbers from the previous two boxes.

5	-1	4	-2	2	+2	4	-2	2
								+2
2	+2	4	-3	1	+3	4		4
-2								-3
4	-1	5	+2	3	-2	5	+4	1

4	-1	3		3	+1	4	+1	5
		-1		-2				-4
1	-1	2		5		5	+4	1
+4				+3		-1		
5	-1	4	-2	2		4	-1	3

www.TANGMATH.com © 2018-2019 Tang Company

Name:_____

NUMTANGA

PACK	LEVEL	WEEK
1	K	8

In each empty box, write the matching value between adjacent cards.

7	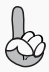
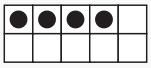	fifteen

15

10	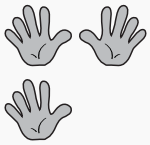
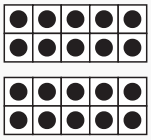	zero

10

9	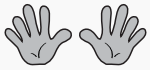
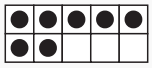	eight

1

0

8

20	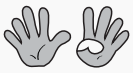
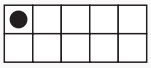	five

5

0	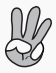
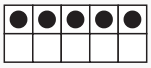	seven

3

3	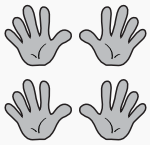
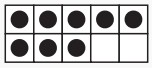	four

9

7

4

2	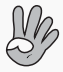
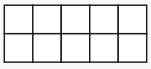	nine

2

6	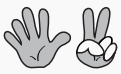
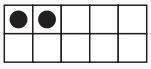	twenty

6

4	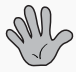
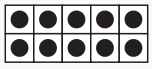	six

www.TANGMATH.com

© 2018-2019 Tang Company

Name:_____

KAKOOMA

PACK	LEVEL	WEEK
1	K	8

In each 4-number group, find the one number that is the sum of two other numbers.
Use all 4 sums to create a final puzzle, then solve for the final answer.

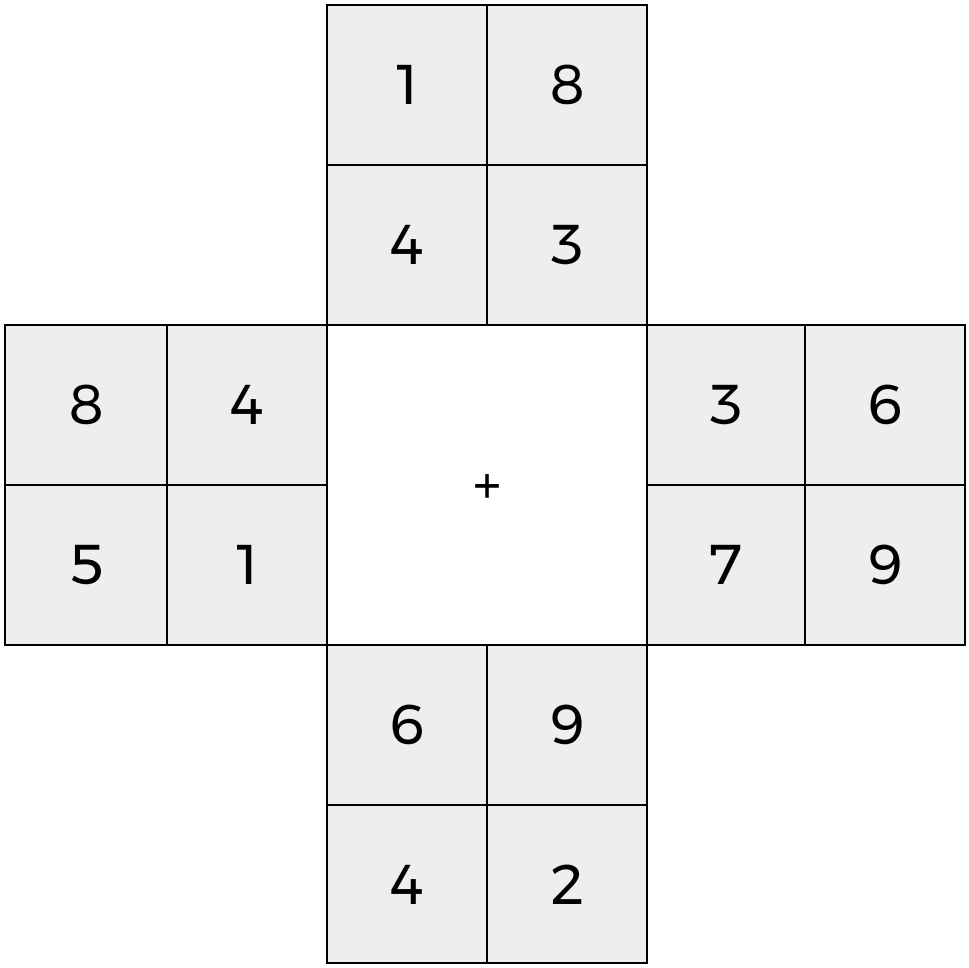

Final Puzzle

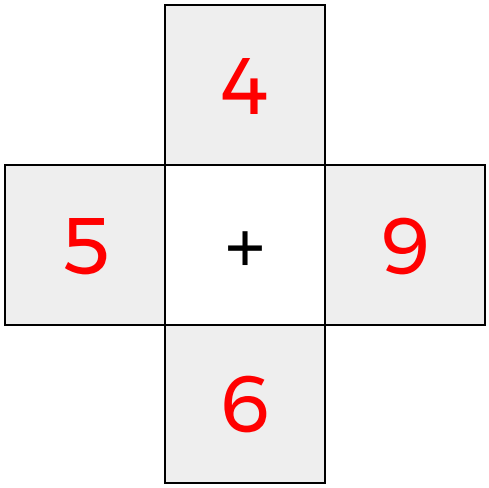

Final Answer

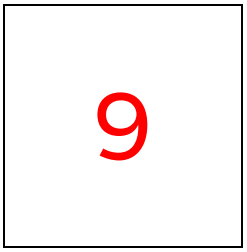

www.TANGMATH.com
© 2018-2019 Tang Company

Name:_____

EQUATO

PACK	LEVEL	WEEK
1	K	8

Fill in the empty boxes to make every horizontal and vertical equation correct.
Read equations left to right and top to bottom. Use every number in the bank once.

1	2	3	4	5
3	=	5	–	2
=		–		=
4	+	1	=	5
–		=		–
1	=	4	–	3

www.TANGMATH.com © 2018-2019 Tang Company