Name:_____

TANGY TUESDAY

PACK	LEVEL	WEEK
1	K	9

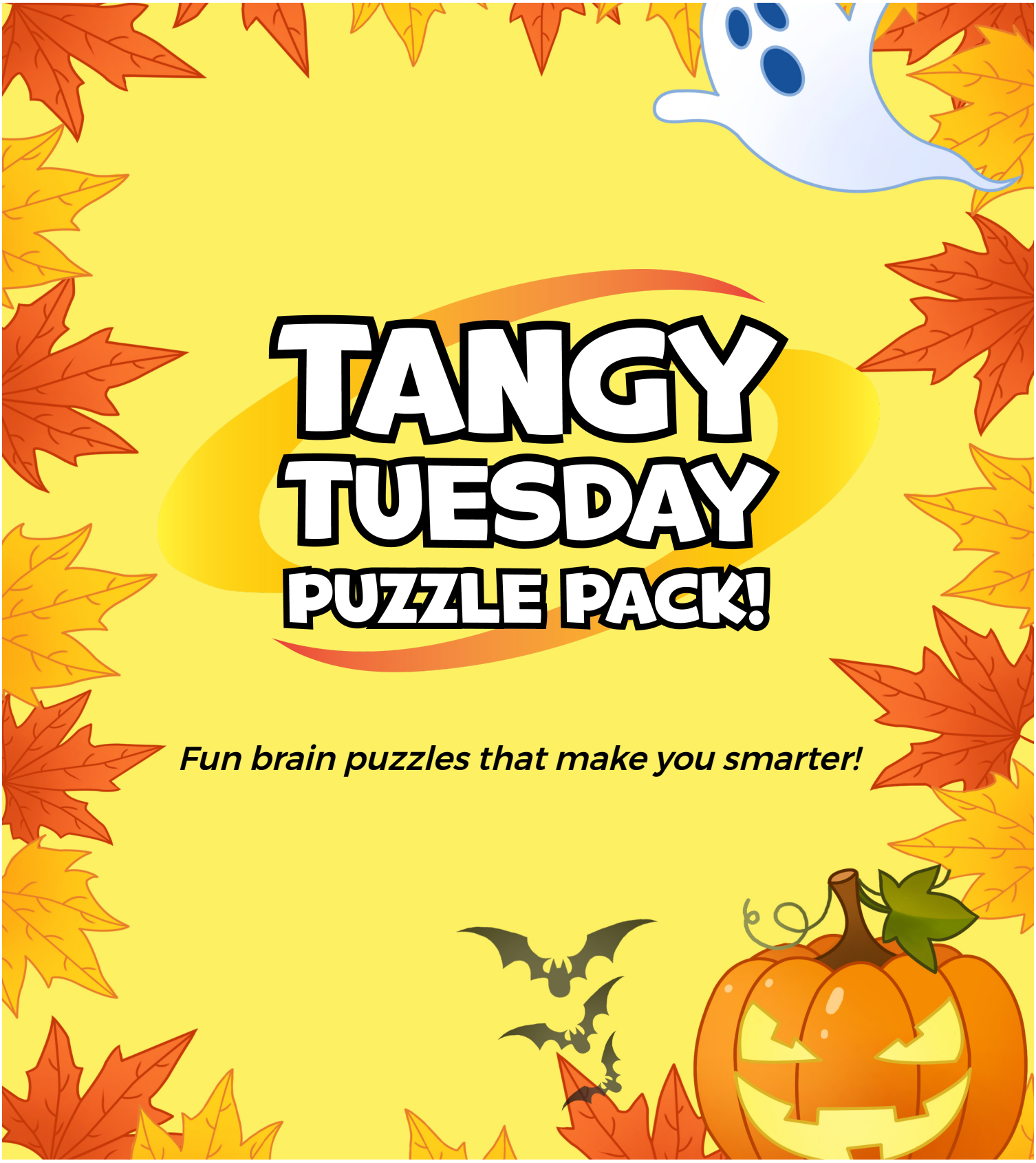

 © 2018-2019 Tang Company

Name:_____

DIGICROSS

PACK	LEVEL	WEEK
1	K	9

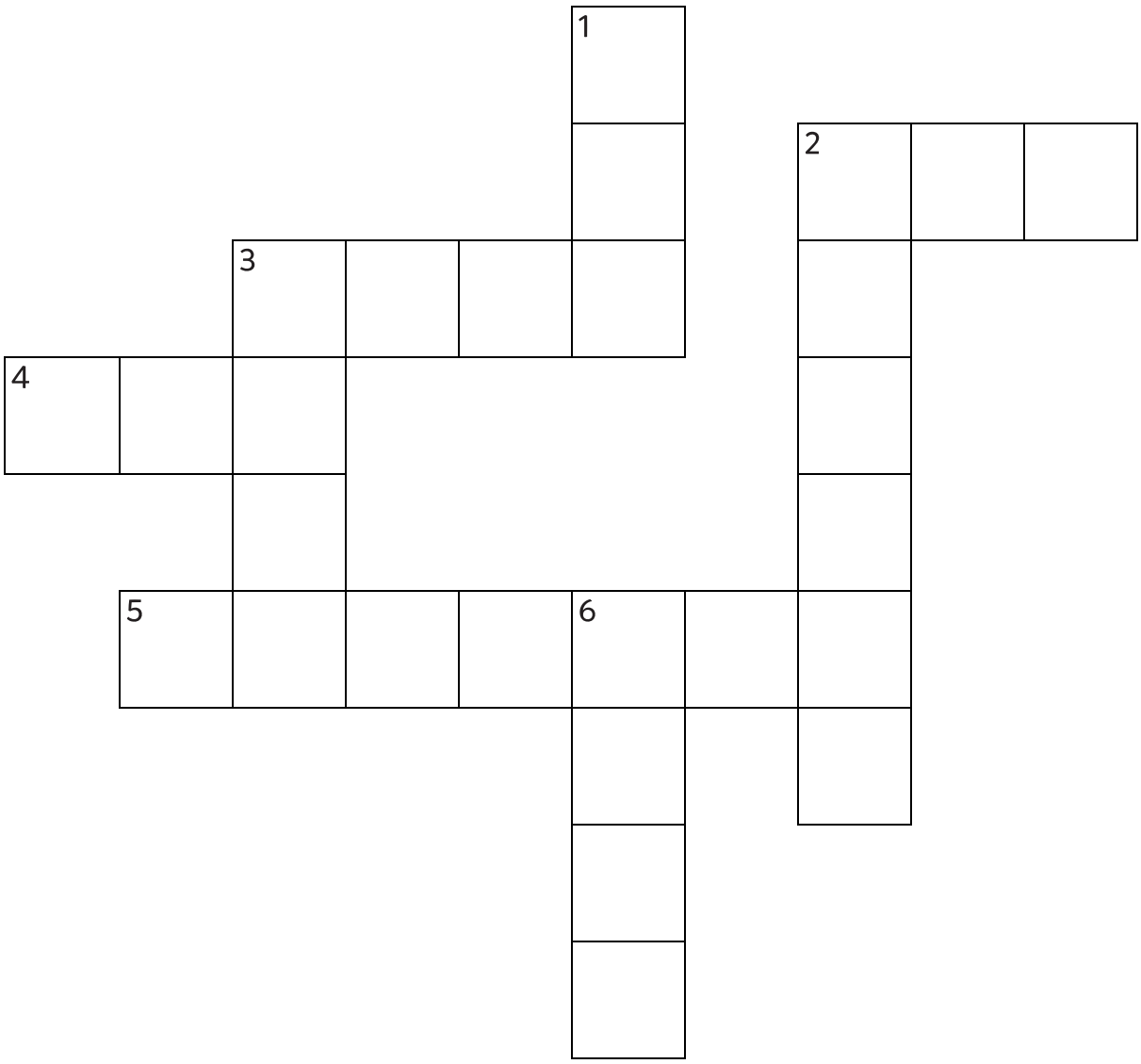

Complete the crossword by filling in a word that fits each clue.

greater four tall two five square one six

ACROSS
2. four plus ____ makes ten
3. 5
4. 1, ____ , 3, 4, 5
5. 5 is ____ than 4

DOWN
1. 1 more than 0
2. a ____ has four sides
3. 2 + 2
6. the opposite of short

© 2018-2019 Tang Company

Name:_____

SNAKE

PACK	LEVEL	WEEK
1	K	9

Fill in each blank box in order, combining the numbers from the previous two boxes.

3	-2				-2		+3	
		+4		+3				-2
	-1						-2	
-2				-2		+3		
	+2		-1				+1	5

5	-1		-2		+2		+1	
								-2
	+1		-1		-3	1		
+2								-2
	-2		+3		-1		+1	

www.TANGMATH.com © 2018-2019 Tang Company

Name:_____

NUMTANGA

PACK	LEVEL	WEEK
1	K	9

In each empty box, write the matching value between adjacent cards.

7	
	fifteen

6	
	twenty

2	
	nine

3	
	four

8	
	one

20	
	five

15	
	three

10	
	zero

4	
	six

www.TANGMATH.com © 2018-2019 Tang Company

Name:_____

KAKOOMA

PACK	LEVEL	WEEK
1	K	9

In each 4-number group, find the one number that is the sum of two other numbers.
Use all 4 sums to create a final puzzle, then solve for the final answer.

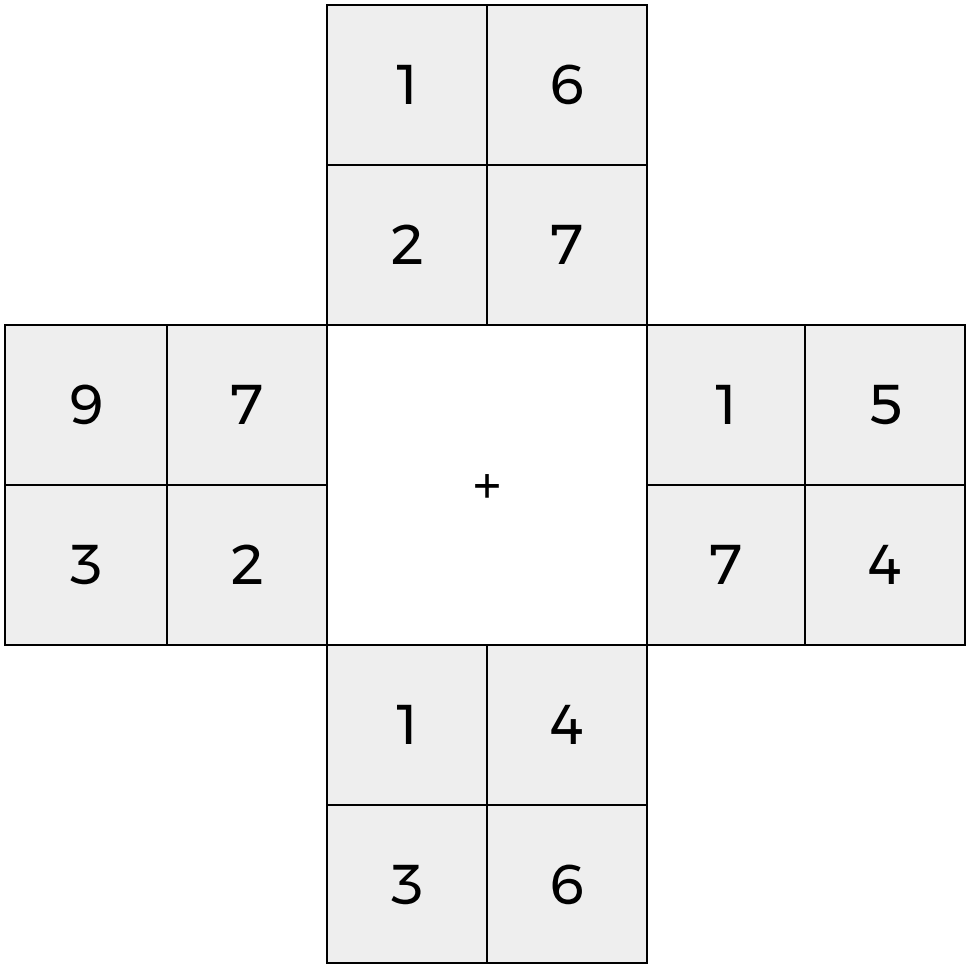

Final Puzzle

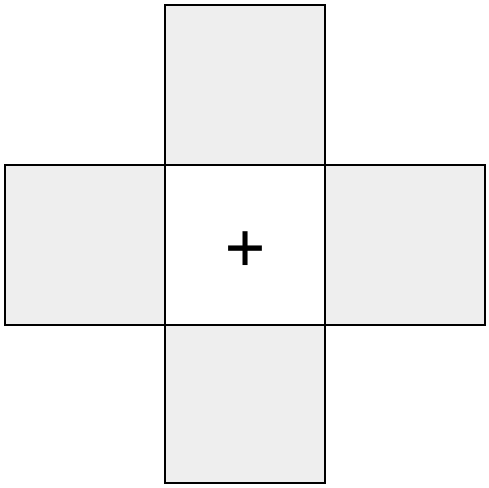

Final Answer

www.TANGMATH.com
© 2018-2019 Tang Company

Name:_____

EQUATO

PACK	LEVEL	WEEK
1	K	9

Fill in the empty boxes to make every horizontal and vertical equation correct.
Read equations left to right and top to bottom. Use every number in the bank once.

1	2	3	4	5
	=	5	−	
+		−		=
3	+		=	
=		=		−
4	−		=	1

© 2018-2019 Tang Company